DATE : 12/09/2021

Test Booklet Code

N4

Admission Xpress

Career Enhancers . Future Planners . Counsellors

Corporate Office : Aakash Tower, 8, Pusa Road, New Delhi-110005. Ph.: 011-47623456

Time : 3 hrs.

Answers & Solutions

for

NEET (UG) - 2021

Max. Marks : 720

Important Instructions :

1. The test is of 3 hours duration and Test Booklet contains 200 multiple choice questions (Four options with a single correct answer). There are two sections in each subject, i.e. Section-A & Section-B. You have to attempt all 35 questions from Section-A & only 10 questions from Section-B out of 15. (Candidates are advised to read all 15 questions in each subject of Section-B before they start attempting the question paper. In the event of a candidate attempting more than ten questions, the first ten questions answered by the candidate shall be evaluated.)
2. Each question carries 4 marks . For each correct response, the candidate will get 4 marks . For every wrong response 1 mark shall be deducted from the total score. Unanswered / unattempted questions will be given no marks. The maximum marks are 720.
3. Use Blue / Black Ball point Pen only for writing particulars on this page/marking responses.
4. Rough work is to be done in the space provided for this purpose in the Test Booklet only.
5. On completion of the test, the candidate must handover the Answer Sheet to the Invigilator before leaving the Room / Hall. The candidates are allowed to take away this Test Booklet with them .
6. The CODE for this Booklet is N4.
7. The candidates should ensure that the Answer Sheet is not folded. Do not make any stray marks on the Answer Sheet. Do not write your Roll No. anywhere else except in the specified space in the Test Booklet/Answer Sheet. Use of whiste fluid for correction is NOT permissible on the Answer Sheet.
8. Each candidate must show on demand his/her Admission Card to the Invigilator.
9. No candidate, without special permission of the Superintendent or Invigilator, would leave his/her seat.
10. Use of Electronic/Manual Calculator is prohibited.
11. The candidates are governed by all Rules and Regulations of the examination with regard to their conduct in the Examination Hall. All cases of unfair means will be dealt with as per Rules and Regulations of this examination.
12. No part of the Test Booklet and Answer Sheet shall be detached under any circumstances.
13. The candidates will write the Correct Test Booklet Code as given in the Test Booklet / Answer Sheet in the Attendance Sheet.

Admission Xpress
Career Enhancers . Future Planners . Counsellors

PHYSICS

SECTION - A

1.

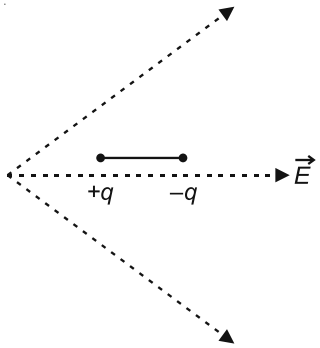

A dipole is placed in an electric field as shown. In which direction will it move?

(1) Towards the right as its potential energy will decrease.

(2) Towards the left as its potential energy will decrease.

(3) Towards the right as its potential energy will increase.

(4) Towards the left as its potential energy will increase.

Answer (1)

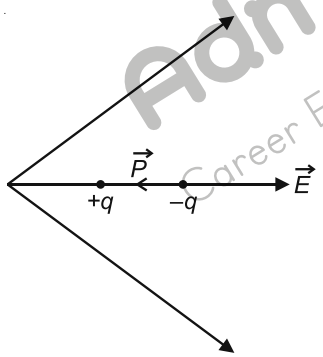

Sol. Potential energy of electric dipole in external electric field $U \quad \vec{P} \ \vec{E}$

Angle between electric field and electric dipole is 180°

U = – PE cos

U = – PE cos180°

U = +PE

On moving towards right electric field strength decrease therefore potential energy decrease.

Net force on electric dipole is towards right and net torque acting on it is zero.

So, it will more towards right.

2. Consider the following statements (A) and (B) and identify the correct answer.

(A) A zener diode is connected in reverse bias, when used as a voltage regulator.

(B) The potential barrier of p-n junction lies between 0.1 V to 0.3 V.

(1) (A) and (B) both are incorrect

(2) (A) is correct and (B) is incorrect.

(3) (A) is incorrect but (B) is correct.

(4) (A) and (B) both are correct.

Answer (2)

Sol.
- In reverse biased, after breakdown, voltage across the zener diode becomes constant. Therefore zener diode is connected in reverse biased when used as voltage regulator.
- Potential barrier of silicon diode is nearly 0.7 V statement A is correct and statement B is incorrect.

3. In a potentiometer circuit a cell of EMF 1.5 V gives balance point at 36 cm length of wire. If another cell of EMF 2.5 V replaces the first cell, then at what length of the wire, the balance point occurs?

(1) 21.6 cm

(2) 64 cm

(3) 62 cm

(4) 60 cm

Answer (4)

Sol. From the application of potentiometer to compare two cells of emfs E_1 and E_2 by balancing lengths ℓ_1 and ℓ_2

$$\frac{E_1}{E_2} \quad \frac{\ell_1}{\ell_2}$$

$$\ell_2 \quad \ell_1\left(\frac{E_2}{E_1}\right) \quad (36\text{ cm})\left(\frac{2.5\text{ V}}{1.5\text{ V}}\right)$$

$$= 60\text{ cm}$$

AdmissionXpress
Career Enhancers . Future Planners . Counsellors

4. Match Column - I and Column - II and choose the correct match from the given choices.

Column - I	Column - II
(A) Root mean square speed of gas molecules	(P) $\frac{1}{3}nm\bar{v}^2$
(B) Pressure exerted by ideal gas	(Q) $\sqrt{\frac{3\,RT}{M}}$
(C) Average kinetic energy of a molecule	(R) $\frac{5}{2}RT$
(D) Total internal energy of 1 mole of a diatomic gas	(S) $\frac{3}{2}k_BT$

(1) (A) - (Q), (B) - (R), (C) - (S), (D) - (P)

(2) (A) - (Q), (B) - (P), (C) - (S), (D) - (R)

(3) (A) - (R), (B) - (Q), (C) - (P), (D) - (S)

(4) (A) - (R), (B) - (P), (C) - (S), (D) - (Q)

Answer (2)

Sol. Root mean square speed of gas molecule

$$\sqrt{\frac{3\,RT}{M}}$$

Pressure exerted by ideal gas $\frac{1}{3}nm\bar{v}^2$

Average kinetic energy of a molecule $\frac{3}{2}k_BT$

Total internal energy of a gas is $(U)\ \frac{1}{2}nfRT$

Here, n = 1

f = 5

$$U\ \frac{5}{2}RT$$

Hence, (A) - (Q), (B) - (P), (C) - (S), (D) - (R)

5. The velocity of a small ball of mass M and density d, when dropped in a container filled with glycerine becomes constant after some time. If the density of glycerine is $\frac{d}{2}$, then the viscous force acting on the ball will be

(1) Mg (2) $\frac{3}{2}Mg$

(3) 2 Mg (4) $\frac{Mg}{2}$

Answer (4)

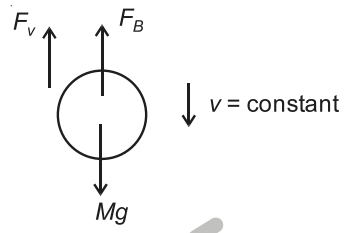

Sol. Let F_v be the viscous force and F_B be the Bouyant force acting on the ball.

Then, when body moves with constant velocity

$Mg = F_B + F_v$ [a = 0]

$F_v = Mg - F_B$

$dVg\ \frac{d}{2}\ Vg$ (M = dVg) V = volume of ball.

$$\frac{d}{2}Vg$$

$$F_v\ \frac{M}{2}g$$

6.

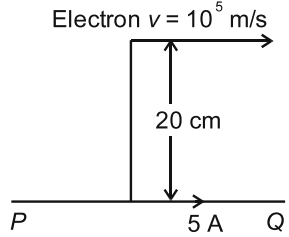

An infinitely long straight conductor carries a current of 5 A as shown. An electron is moving with a speed of 10^5 m/s parallel to the conductor. The perpendicular distance between the electron and the conductor is 20 cm at an instant. Calculate the magnitude of the force experienced by the electron at that instant.

(1) 8×10^{-20} N (2) 4×10^{-20} N

(3) 8×10^{-20} N (4) 4×10^{-20} N

Answer (3)

AdmissionXpress
Career Enhancers . Future Planners . Counsellors

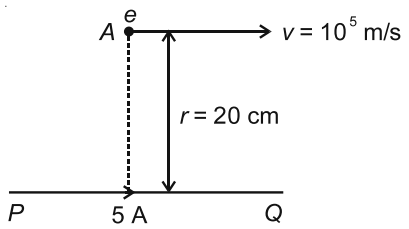

Sol. Magnetic field produced due to current carrying wire at point 'A'

$B \quad \frac{0}{4}\frac{2I}{r}$

$B \quad \frac{10^{7} \quad 2 \quad 5}{20 \quad 10^{2}} \quad \frac{1}{2} \quad 10^{5}$ (Tesla), upward to the plane of paper

Now, force acting on electron due to this field

$\vec{F} \quad q \ \vec{v} \quad \vec{B}$

$|\vec{F}| \quad 1.6 \quad 10^{19} \quad 10^{5} \quad \frac{1}{2} \quad 10^{5}$

$= 0.8 \times 10^{-19}$ N

$|\vec{F}| \quad 8 \quad 10^{20}$ N

7. Polar molecules are the molecules

(1) Acquire a dipole moment only in the presence of electric field due to displacement of charges

(2) Acquire a dipole moment only when magnetic field is absent

(3) Having a permanent electric dipole moment

(4) Having zero dipole moment

Answer (3)

Sol. In polar molecules, the centre of positive charges does not coincide with the centre of negative charges.

Hence, these molecules have a permanent electric dipole moment of their own.

8. A capacitor of capacitance ' C', is connected across an ac source of voltage V, given by

$V = V_0 \sin \ t$

The displacement current between the plates of the capacitor, would then be given by

(1) $I_d \quad \frac{V_0}{C}\cos \ t$ (2) $I_d \quad \frac{V_0}{C}\sin \ t$

(3) $I_d = V_0 \ C\sin \ t$ (4) $I_d = V_0 \ C\cos \ t$

Answer (4)

Sol. Given $V = V_0 \sin \ t$ (1)

Now displacement current I_d is given by

$I_d \quad C\frac{dV}{dt}$

$C\frac{d}{dt}(V_0 \sin \ t)$ (using equation 1)

$= C(V_0 \ )\cos \ t$

$I_d = V_0 \ C\cos \ t$

9. A lens of large focal length and large aperture is best suited as an objective of an astronomical telescope since

(1) A large aperture contributes to the quality and visibility of the images.

(2) A large area of the objective ensures better light gathering power.

(3) A large aperture provides a better resolution.

(4) All of the above

Answer (4)

Sol. With larger aperture of objective lens, the light gathering power in telescope is high.

Also, the resolving power or the ability to observe two objects distinctly also depends on the diameter of the objective. Thus objective of large diameter is preferred.

Also, with large diameters fainter objects can be observed. Hence it also contributes to the better quality and visibility of images.

Hence, all options are correct.

10. A cup of coffee cools from 90°C to 80°C in t minutes, when the room temperature is 20°C. The time taken by a similar cup of coffee to cool from 80°C to 60°C at a room temperature same at 20°C is

(1) $\frac{13}{5}t$

(2) $\frac{10}{13}t$

(3) $\frac{5}{13}t$

(4) $\frac{13}{10}t$

Answer (1)

Admission Xpress
Career Enhancers . Future Planners . Counsellors

Admission Xpress
Career Enhancers . Future Planners . Counsellors

Sol. From Average form of Newton's law of cooling

$$\left(\frac{T_1 \quad T_2}{2} \quad T_s\right)K \quad \frac{T_1 \quad T_2}{t}$$

T_1 and T_2 are initial and final temperature and T_s is surrounding temperature.

$$\Rightarrow \quad K\left[\frac{90 \quad 80}{2} \quad 20\right] \quad \frac{90 \quad 80}{t}$$

$$\Rightarrow \quad K \quad 65 \quad \frac{10}{t}$$

$$\Rightarrow K \quad \frac{2}{13t}$$

In second case,

$$K\left(\frac{80 \quad 60}{2} \quad 20\right) \quad \frac{80 \quad 60}{t_1}$$

$$\Rightarrow \quad K \quad 50 \quad \frac{20}{t_1}$$

$$\Rightarrow \frac{2}{13t} \quad 50 \quad \frac{20}{t_1}$$

$$\Rightarrow t_1 \quad \frac{13t}{5}$$

11. A nucleus with mass number 240 breaks into two fragments each of mass number 120, the binding energy per nucleon of unfragmented nuclei is 7.6 MeV while that of fragments is 8.5 MeV. The total gain in the Binding Energy in the process is

(1) 9.4 MeV (2) 804 MeV

(3) 216 MeV (4) 0.9 MeV

Answer (3)

Sol. Mass number of reactant = 240

BE per nucleon = 7.6 MeV

Mass number of products = 120

BE per nucleon of product = 8.5 MeV

Total gain in BE = (BE) of products – (BE) of reactants.

= [120 + 120] × 8.5 – [240] × 7.6

= (240) × 8.5 – 240 × 7.6

= (2040 – 1824) MeV

Gain in BE = 216 MeV

12. A radioactive nucleus ${}^{A}_{Z}X$ undergoes spontaneous decay in the sequence

${}^{A}_{Z}X \quad {}_{Z\ 1}B \quad {}_{Z\ 3}C \quad {}_{Z\ 2}D$, where Z is the atomic number of element X. The possible decay particles in the sequence are

(1) , $^{+}$, $^{-}$ (2) $^{+}$, , $^{-}$

(3) $^{-}$, , $^{+}$ (4) , $^{-}$, $^{+}$

Answer (2)

Sol. On $^{+}$ decay atomic number decreases by 1

On $^{-1}$ decay atomic number increases by 1

On decay atomic number decreases by 2

${}^{A}_{Z}X \quad \text{decay} \quad {}_{Z\ 1}B \quad \text{decay} \quad {}_{Z\ 3}C \quad \text{decay} \quad {}_{Z\ 2}D$

Hence correct order of decay are $^{+}$, , $^{-}$

13. The half-life of a radioactive nuclide is 100 hours. The fraction of original activity that will remain after 150 hours would be

(1) $\frac{1}{2\sqrt{2}}$

(2) $\frac{2}{3}$

(3) $\frac{2}{3\sqrt{2}}$

(4) $\frac{1}{2}$

Answer (1)

Sol. The activity of a radioactive substance is given as

$$A \quad A_0\left(\frac{1}{2}\right)^{\frac{t}{T_{1/2}}}$$

Now, $\frac{A}{A_0} \quad \left(\frac{1}{2}\right)^{\frac{t}{T_{1/2}}}$

$$\frac{A}{A_0} \quad \left(\frac{1}{2}\right)^{\frac{150}{100}}$$

$$\frac{A}{A_0} \quad \left(\frac{1}{2}\right)^{\frac{3}{2}}$$

$$\frac{A}{A_0} \quad \frac{1}{2\sqrt{2}}$$

AdmissionXpress
Career Enhancers . Future Planners . Counsellors

14. If E and G respectively denote energy and gravitational constant, then $\frac{E}{G}$ has the dimensions of

(1) $[M][L^{-1}][T^{-1}]$

(2) $[M][L^{0}][T^{0}]$

(3) $[M^{2}][L^{-2}][T^{-1}]$

(4) $[M^{2}][L^{-1}][T^{0}]$

Answer (4)

Sol. Dimensional formula of energy

$[E] = [M^{1} L^{2} T^{-2}]$ ...(I)

Dimensional formula of gravitational constant

$[G] = [M^{-1} L^{3} T^{-2}]$ ...(II)

From (I) & (II)

$$\frac{[E]}{[G]} \quad \frac{[M^{1} L^{2} T^{2}]}{[M^{1} L^{3} T^{2}]}$$

$= [M^{2} L^{-1} T^{0}]$

Hence, dimensions of $\left[\frac{E}{G}\right]$ $[M^{2} L^{-1} T^{0}]$

So, correct option is (4).

15. A spring is stretched by 5 cm by a force 10 N. The time period of the oscillations when a mass of 2 kg is suspended by it is

(1) 6.28 s (2) 3.14 s

(3) 0.628 s (4) 0.0628 s

Answer (3)

Sol. For a spring, $kx = F$

given $x = 5$ cm, $F = 10$ N

$k(5 \times 10^{-2}) = 10$

$$\Rightarrow k \quad \frac{1000}{5} \quad 200 \text{ N/m}$$

Now, for spring-mass system undergoing SHM

$$T \quad 2\sqrt{\frac{m}{k}}$$

Given, $m = 2$ kg

$$\Rightarrow T \quad 2\sqrt{\frac{2}{200}} \quad \frac{2}{10} \quad 0.628 \text{ s}$$

16. Two charged spherical conductors of radius R_1 and R_2 are connected by a wire. Then the ratio of surface charge densities of the spheres ($_1/\ _2$) is

(1) $\frac{R_2}{R_1}$ (2) $\sqrt{\left(\frac{R_1}{R_2}\right)}$

(3) $\frac{R_1^2}{R_2^2}$ (4) $\frac{R_1}{R_2}$

Answer (1)

Sol.

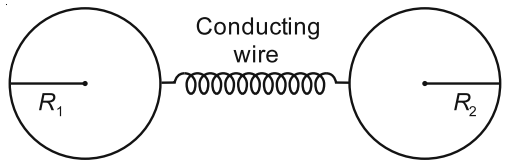

When two conductors are connected by a conducting wire, then the two conductors should have same potential.

so, $V_1 = V_2$

$$\frac{1}{4\ \ _0}\frac{Q_1}{R_1} \quad \frac{1}{4\ \ _0}\frac{Q_2}{R_2}$$

$$\Rightarrow \frac{1}{4\ \ _0}\frac{Q_1}{R_1}\frac{R_1}{R_1} \quad \frac{1}{4\ \ _0}\frac{Q_2}{R_2}\frac{R_2}{R_2}$$

$$\Rightarrow \frac{Q_1R_1}{4\ R_1^2\ _0} \quad \frac{Q_2R_2}{4\ R_2^2\ _0}$$

$$\Rightarrow \frac{_1R_1}{_0} \quad \frac{_2R_2}{_0}$$

$$\Rightarrow \frac{_1}{_2} \quad \frac{R_2}{R_1}$$

17. The electron concentration in an n-type semiconductor is the same as hole concentration in a p-type semiconductor. An external field (electric) is applied across each of them. Compare the currents in them.

(1) Current in p-type > current in n-type

(2) Current in n-type > current in p-type.

(3) No current will flow in p-type, current will only flow in n-type

(4) Current in n-type = current in p-type

Answer (2)

Admission Xpress
Career Enhancers . Future Planners . Counsellors

Sol. The current through a semiconductor is

$I = neAv_d$

$I = neA \quad E$

$$\frac{I_n}{I_p} \quad \frac{n_e eA \quad {}_e E}{n_h eA \quad {}_h E}$$

$$\frac{I_n}{I_p} \quad \frac{e}{h}$$

$e \quad h$

$I_n > I_p$

18. A screw gauge gives the following readings when used to measure the diameter of a wire

Main scale reading : 0 mm

Circular scale reading : 52 divisions

Given that 1 mm on main scale corresponds to 100 divisions on the circular scale. The diameter of the wire from the above data is

(1) 0.026 cm (2) 0.26 cm

(3) 0.052 cm (4) 0.52 cm

Answer (3)

Sol. Here, pitch of the screw gauge, $P = 1$ mm

Number of circular division, $n = 100$

Thus least count $LC \quad \frac{P}{n} \quad \frac{1}{100} \quad 0.01$ mm

$= 0.001$ cm

So, diameter of the wire = MSR + (CSR × LC)

$= 0 + (52 \times 0.001$ cm)

$= 0.052$ cm

19.

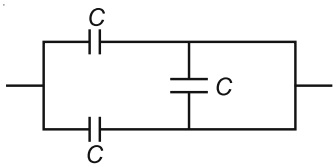

The equivalent capacitance of the combination shown in the figure is

(1) 2C (2) $\frac{C}{2}$

(3) $\frac{3C}{2}$ (4) 3C

Answer (1)

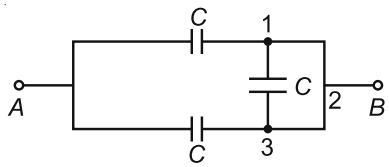

Sol. Given circuit is

Points 1, 2, 3 are at same potential (as they are connected by conducting wire)

So the capacitor is short circuited. It does not store any charge.

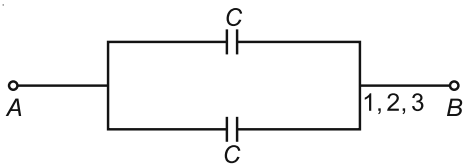

The circuit can be redrawn as

$C_{AB} = C + C = 2C$ (Parallel combination)

20. The number of photons per second on an average emitted by the source of monochromatic light of wavelength 600 nm, when it delivers the power of 3.3×10^{-3} watt will be ($h = 6.6 \times 10^{-34}$ J s)

(1) 10^{17}

(2) 10^{16}

(3) 10^{15}

(4) 10^{18}

Answer (2)

Sol. The power of a source is given as

$$P \quad \frac{E}{t} \quad \frac{n}{t}\left(\frac{hc}{}\right)$$

$$\frac{n}{t} \quad \frac{P}{\left(\frac{hc}{}\right)}$$

(Here $\frac{n}{t}$ is number of photons emitted per second)

$$\frac{n}{t} \quad \frac{3.3 \quad 10^{3} \quad 6 \quad 10^{7}}{6.6 \quad 10^{34} \quad 3 \quad 10^{8}}$$

$= 10^{16}$ photons per second

AdmissionXpress
Career Enhancers . Future Planners . Counsellors

21. A parallel plate capacitor has a uniform electric field '$\vec{E}$' in the space between the plates. If the distance between the plates is ' d' and the area of each plate is 'A', the energy stored in the capacitor is

($_0$ = permittivity of free space)

(1) $_0EAd$ (2) $\frac{1}{2}\,_0E^2Ad$

(3) $\frac{E^2Ad}{_0}$ (4) $\frac{1}{2}\,_0E^2$

Answer (2)

Sol.

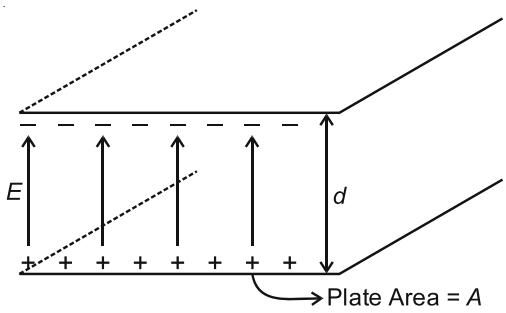

Energy density associated with electric field is given by

$$u \quad \frac{dU}{dV} \quad \frac{1}{2}\,_0E^2$$

$$\Rightarrow \quad dU \quad \frac{1}{2}\,_0E^2dV$$

Total energy stored in the space between the capacitor will be

$$U \quad \int dU \quad \int \frac{1}{2}\,_0E^2dV$$

$$\frac{1}{2}\,_0E^2\int dV \qquad [E \text{ is constant}]$$

$$\frac{1}{2}\,_0E^2V \quad \frac{1}{2}\,_0E^2Ad \qquad [V \quad Ad]$$

22. A body is executing simple harmonic motion with frequency ' n', the frequency of its potential energy is

(1) 2 n (2) 3 n

(3) 4 n (4) n

Answer (1)

Sol. Equation of displacement of particle executing SHM is given by x = Asin(t +) ...(I)

Potential energy of particle executing SHM is given by

$$U \quad \frac{1}{2}kx^2$$

$$\frac{1}{2}kA^2\sin^2 \quad t \qquad \text{...(II)}$$

From I and II, it is clear that

Time period of x = Asin(t +) is

$$T_1 \quad \frac{2}{} \quad \Rightarrow \text{ frequency } n_1 \quad \frac{}{2}$$

while time period of $x^2 = A^2\sin^2($ t +) is

$$T_2 \quad — \quad \Rightarrow \text{ frequency } n_2 \quad —$$

Hence $n_2 = 2\,n_1$

23.

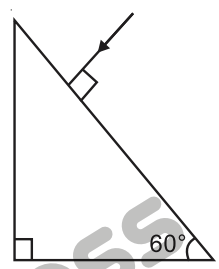

Find the value of the angle of emergence from the prism. Refractive index of the glass is $\sqrt{3}$.

(1) 30° (2) 45°

(3) 90° (4) 60°

Answer (4)

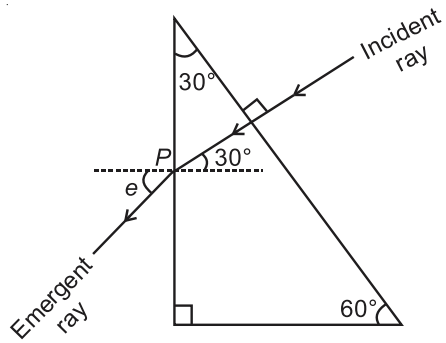

Sol. From the ray diagram shown in the figure.

At point P, from Snell's law

$$\frac{\sin i}{\sin r} \quad \frac{\text{air}}{\text{Prism}}$$

$$\frac{\sin 30}{\sin e} \quad \frac{1}{\sqrt{3}} \qquad (\ r = \quad e \text{ emergent angle})$$

$$\sin e \quad \sqrt{3}\ \frac{1}{2}$$

e = 60°

AdmissionXpress
Career Enhancers . Future Planners . Counsellors

24. For a plane electromagnetic wave propagating in x-direction, which one of the following combination gives the correct possible directions for electric field (E) and magnetic field (B) respectively?

(1) $\hat{j}\ \hat{k},\ \hat{j}\ \hat{k}$ (2) $\hat{j}\ \hat{k},\ \hat{j}\ \hat{k}$

(3) $\hat{j}\ \hat{k},\ \hat{j}\ \hat{k}$ (4) $\hat{j}\ \hat{k},\ \hat{j}\ \hat{k}$

Answer (1)

Sol. Direction of propagation of electromagnetic waves is along $\vec{E}\ \vec{B}$

Given that direction of propagation is along x-axis

(1) $\hat{j}\ \hat{k}\quad \hat{j}\ \hat{k}\quad 2\hat{i}$

(2) $\hat{j}\ \hat{k}\ \left[\ \hat{j}\ \hat{k}\ \right]\ 0$

(3) $\hat{j}\ \hat{k}\quad \hat{j}\ \hat{k}\quad 0$

(4) $\hat{j}\ \hat{k}\quad \hat{j}\ \hat{k}\quad 0$

Option (1) is correct.

25. A convex lens ' A' of focal length 20 cm and a concave lens ' B' of focal length 5 cm are kept along the same axis with a distance ' d' between them. If a parallel beam of light falling on ' A' leaves ' B' as a parallel beam, then the distance ' d' in cm will be

(1) 15 (2) 50

(3) 30 (4) 25

Answer (1)

Sol.

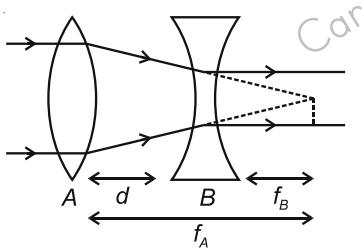

Parallel beam of light after refraction from convex lens converge at the focus of convex lens. In question it is given light after refraction pass through concave lens becomes parallel. Therefore light refracted from convex lens virtually meet at focus of concave lens.

According to above ray diagram $d = f_A - f_B$

$= 20 - 5 = 15$ cm

26. A small block slides down on a smooth inclined plane, starting from rest at time $t = 0$. Let S_n be the distance travelled by the block in the interval $t = n - 1$ to $t = n$. Then, the ratio $\frac{S_n}{S_{n\ 1}}$ is

(1) $\frac{2n\ \ 1}{2n\ \ 1}$ (2) $\frac{2n\ \ 1}{2n\ \ 1}$

(3) $\frac{2n}{2n\ \ 1}$ (4) $\frac{2n\ \ 1}{2n}$

Answer (1)

Sol. Suppose is inclination of inclined plane acceleration along inclined plane $a = g\sin$

S_n = distance travelled by object during n th second.

Initial speed $u = 0$

By equation of uniformly accelerated motion

$$S_n\quad u\quad \frac{a}{2}(2n\quad 1)$$

$$S_n\quad 0\quad \frac{g\sin}{2}(2n\quad 1)\quad \frac{g\sin}{2}(2n\quad 1) \qquad ...(i)$$

Distance travelled during (n + 1) th second.

$$S_{n\ 1}\quad 0\quad \frac{g\sin}{2}[2(n\quad 1)\quad 1]\quad \frac{g\sin}{2}(2n\quad 1) \qquad ...(ii)$$

Dividing equations (i) and (ii)

$$\frac{S_n}{S_{n\ 1}}\quad \frac{(2n\quad 1)}{(2n\quad 1)}$$

27.

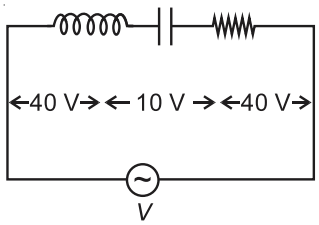

An inductor of inductance L, a capacitor of capacitance C and a resistor of resistance ' R' are connected in series to an ac source of potential difference ' V' volts as shown in figure.

Potential difference across L, C and R is 40 V, 10 V and 40 V, respectively. The amplitude of current flowing through LCR series circuit is $10\sqrt{2}$ A. The impedance of the circuit is

(1) $\frac{5}{\sqrt{2}}$ (2) 4

(3) 5 (4) $4\sqrt{2}$

Answer (3)

AdmissionXpress
Career Enhancers . Future Planners . Counsellors

Sol. $V_L = 40$ volt

$V_R = 40$ volt

$V_C = 10$ volt

Now, $V_{RMS} \quad \sqrt{V_R^2 \quad V_L \quad V_C}^{\,2}$

$\sqrt{(40)^2 \quad (40 \quad 10)^2} \quad 50$ V

$I_{RMS} \quad \frac{I_0}{\sqrt{2}} \quad \frac{10\sqrt{2}}{\sqrt{2}} \quad 10$ A

$\Theta \quad V_{RMS} \quad I_{RMS} \quad Z$

$Z \quad \frac{V_{RMS}}{I_{RMS}} \quad \frac{50}{10} \quad 5$

28. If force [F], acceleration [A] and time [T] are chosen as the fundamental physical quantities. Find the dimensions of energy.

(1) $[F][A][T^{\ 2}]$ (2) $[F][A][T^{\ -1}]$

(3) $[F][A^{\ -1}][T]$ (4) $[F][A][T]$

Answer (1)

Sol. Energy, $E \quad F^aA^bT^c$

$[E] = [F^{\ a}][A^b][T^c]$

$[ML^2T^{-2}] = [MLT^{\ -2}]^a\ [LT^{-2}]^b\ [T]^c$

$[ML^2T^{-2}] = [M^aL^{a+b}\ T^{-2a-2b+c}]$

Comparing dimensions on both sides.

$a = 1;\ a + b = 2$ and $-2 = -2 \quad a - 2b + c$

$b = 1 \qquad -2 = -2 - 2 + \quad c$

$c = 2$

$[E] = [FAT^{\ 2}]$

29. Column-I gives certain physical terms associated with flow of current through a metallic conductor.

Column-II gives some mathematical relations involving electrical quantities. Match Column-I and Column-II with appropriate relations.

Column-I		Column-II	
(A) Drift Velocity	(P)	$\frac{m}{ne^2}$	
(B) Electrical Resistivity	(Q)	nev_d	
(C) Relaxation Period	(R)	$\frac{eE}{m}$	
(D) Current Density	(S)	$\frac{E}{J}$	

(1) (A) - (R), (B) - (S), (C) - (Q), (D) - (P)

(2) (A) - (R), (B) - (P), (C) - (S), (D) - (Q)

(3) (A) - (R), (B) - (Q), (C) - (S), (D) - (P)

(4) (A) - (R), (B) - (S), (C) - (P), (D) - (Q)

Answer (4)

Sol. Drift velocity, $v_d \quad \frac{eE}{m}$

Electrical resistivity, $\frac{1}{\ } \quad \frac{E}{J}$

Relaxation period, $\frac{m}{ne^2}$

Current density, $J \quad \frac{I}{A} \quad nev_d$

(A) - (R), (B) - (S), (C) - (P), (D) - (Q)

30. The escape velocity from the Earth's surface is v. The escape velocity from the surface of another planet having a radius, four times that of Earth and same mass density is

(1) 2 v (2) 3 v

(3) 4 v (4) v

Answer (3)

Sol. Escape velocity from the Earth's surface

$v_e \quad \sqrt{\frac{2GM}{R}}$

$\sqrt{\frac{2G \quad \frac{4}{3} \quad R^3}{R}}$

$\sqrt{\frac{8G}{3} R^2}$

$v_e \quad R$ (For same density)

$\frac{v}{v_1} \quad \frac{R}{4R}$

$v_1 = 4$ v

31. An electromagnetic wave of wavelength ' ' is incident on a photosensitive surface of negligible work function. If ' m' mass is of photoelectron emitted from the surface has de-Broglie wavelength $_d$, then

(1) $_d \quad \left(\frac{2mc}{h}\right)^{\ 2}$ (2) $\left(\frac{2mc}{h}\right)^{\ 2}_{\ d}$

(3) $\left(\frac{2h}{mc}\right)^{\ 2}_{\ d}$ (4) $\left(\frac{2m}{hc}\right)^{\ 2}_{\ d}$

Answer (2)

AdmissionXpress
Career Enhancers . Future Planners . Counsellors

Sol. As per Einstein's photoelectric equation

$$\frac{hc}{\quad} \quad {}_0 \quad k$$

${}_0$: work function

k = maximum kinetic energy of photoelectrons

As per question, 0

$$\frac{hc}{\quad} \quad k \quad \frac{P^2}{2m} \Rightarrow P \quad \sqrt{\frac{2mhc}{\quad}}$$

Now De-broglie wavelength,

$$_d \quad \frac{h}{P} \quad \frac{h}{\sqrt{2mhc/\quad}}$$

$$\Rightarrow \sqrt{\quad} \quad {}_d\sqrt{\frac{2mc}{h}}$$

$$\Rightarrow \quad \left(\frac{2mc}{h}\right)^{2}_{d}$$

32. The effective resistance of a parallel connection that consists of four wires of equal length, equal area of cross-section and same material is 0.25 . What will be the effective resistance if they are connected in series?

(1) 0.5 (2) 1

(3) 4 (4) 0.25

Answer (3)

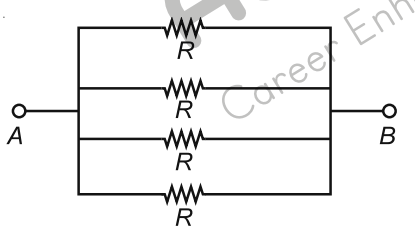

Sol. All the wires are identical and of same material so they will have same value of resistance. Let it be R. When these are (four) connected in parallel.

$$R_P \quad \frac{R}{4} \qquad \left(\frac{1}{R_P} \quad \frac{1}{R_1} \quad \frac{1}{R_2} \quad \frac{1}{R_3} \quad \frac{1}{R_4}\right)$$

Given $R_P = 0.25$

$$0.25 \quad \frac{R}{4}$$

R = 1

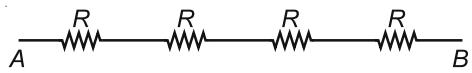

Now these four resistances are arranged in series

$R_S = R + R + R + R = 4R$

$R_S = 4 \times 1 = 4$

33. A particle is released from height S from the surface of the Earth. At a certain height its kinetic energy is three times its potential energy. The height from the surface of earth and the speed of the particle at that instant are respectively

(1) $\frac{S}{4}, \frac{\sqrt{3gS}}{2}$ (2) $\frac{S}{2}, \frac{\sqrt{3gS}}{2}$

(3) $\frac{S}{4}, \sqrt{\frac{3gS}{2}}$ (4) $\frac{S}{4}, \frac{3gS}{2}$

Answer (3)

Sol. Let required height of body is y.

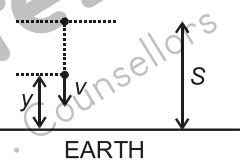

When body from rest falls through height (S – y) Then under constant acceleration

$v^2 = 0^2 + 2g(S - y)$

$$v \quad \sqrt{2g(S \quad y)} \qquad ...(1)$$

When body is at height y above ground. Potential energy of body of mass m

U = mgy

As per given condition kinetic energy, K = 3 U

$$\frac{1}{2}m(v)^2 \quad 3 \quad mg(y)$$

$$\frac{1}{2} \quad m \quad 2g(S \quad y) \quad 3 \quad mgy \qquad \text{(using (1))}$$

S – y = 3 y

$$y \quad \frac{S}{4} \qquad ...(2)$$

$$v \quad \sqrt{2 \quad g\left(S \quad \frac{S}{4}\right)} \quad \sqrt{\frac{3gS}{2}} \qquad ...(3)$$

AdmissionXpress
Career Enhancers . Future Planners . Counsellors

34. Water falls from a height of 60 m at the rate of 15 kg/s to operate a turbine. The losses due to frictional force are 10% of the input energy. How much power is generated by the turbine?

(g = 10 m/s ^{2})

(1) 8.1 kW (2) 12.3 kW

(3) 7.0 kW (4) 10.2 kW

Answer (1)

Sol. Incident power on turbine = $\frac{d\ mgh}{dt}$

$gh\frac{dm}{dt}$

= 10 × 60 × 15

= 9000 W

Now, losses are 10%

power generated = $\left(1\ \frac{10}{100}\right)\ 9000$

= 8100 W

= 8.1 kW

35. A thick current carrying cable of radius ' R' carries current 'I' uniformly distributed across its cross-section. The variation of magnetic field B(r) due to the cable with the distance ' r' from the axis of the cable is represented by

(1)
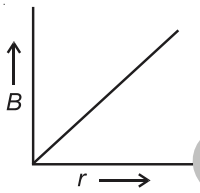

(2)
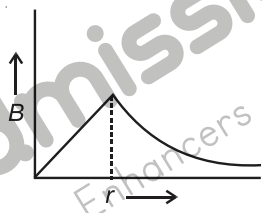

(3)
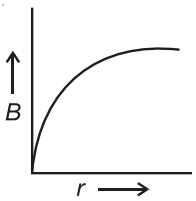

(4)
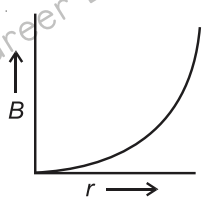

Answer (2)

Sol. From Ampere's circuital law

$B\ \frac{_0 I}{2\ R^2}\ r$ if r < R B_{inside} r

$B\ \frac{_0 I}{2\ r}$ if r R $B_{outside}$ $\frac{1}{r}$

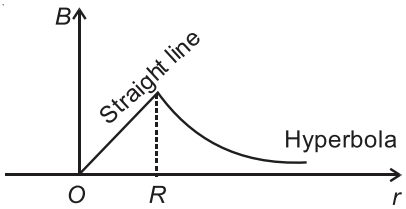

Hence the correct plot of magnetic field B with distance r from axis of cable is given as

SECTION - B

36. A uniform conducting wire of length 12 a and resistance ' R' is wound up as a current carrying coil in the shape of,

(i) an equilateral triangle of side ' a'.

(ii) a square of side ' a'.

The magnetic dipole moments of the coil in each case respectively are

(1) 3 Ia^2 and Ia^2 (2) 3 Ia^2 and 4 Ia^2

(3) 4 Ia^2 and 3 Ia^2 (4) $\sqrt{3}$ Ia^2 and 3 Ia^2

Answer (4)

Sol. Current in the loop will be $\frac{V}{R}$ I which is same for both loops.

Now magnetic moment of Triangle loop = NIA

$M_1\ \left(\frac{12a}{3a}\right)\ I\ \frac{\sqrt{3}}{4}a^2\ =\ \sqrt{3}Ia^2$

and magnetic moment of square loop = N IA

$\left(\frac{12a}{4a}\right)\ I\ a^2$

$M_2\ \ 3Ia^2$

37. A step down transformer connected to an ac mains supply of 220 V is made to operate at 11 V, 44 W lamp. Ignoring power losses in the transformer, what is the current in the primary circuit?

(1) 0.4 A (2) 2 A

(3) 4 A (4) 0.2 A

Answer (4)

Sol. In ideal transformer:

Input power = Output power

$V_P I_P = V_S I_S$ = Given power

220 × I_P = 44

I_P = 0.2 A

Admission Xpress
Career Enhancers . Future Planners . Counsellors

38.

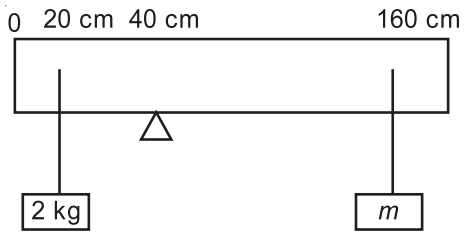

A uniform rod of length 200 cm and mass 500 g is balanced on a wedge placed at 40 cm mark. A mass of 2 kg is suspended from the rod at 20 cm and another unknown mass ' m' is suspended from the rod at 160 cm mark as shown in the figure. Find the value of ' m' such that the rod is in equilibrium. (g = 10 m/s ^{2})

(1) $\frac{1}{3}$ kg (2) $\frac{1}{6}$ kg

(3) $\frac{1}{12}$ kg (4) $\frac{1}{2}$ kg

Answer (3)

Sol. Given that

Mass of rod = 500 g; Length of rod = 200 cm

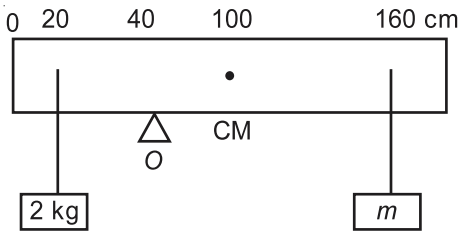

Rod will be in equilibrium, when net torque about point O will be zero.

Torque at point O due to 2 kg mass

$\vec{\ } \quad \vec{r} \quad \vec{F} \quad rF\sin \quad \hat{n}$

$_1 \quad 20 \quad 20 \quad 10^2 \quad \sin 90^\circ \ \hat{k} \quad 4 \text{ N m } \hat{k}$

Torque due to mass of rod :

$_2 \quad 5 \quad 60 \quad 10^2 \quad \sin 90^\circ \ -\hat{k} \quad 3 \text{ N m } \hat{k}$

Torque due to mass m

$_3 \quad mg \quad 120 \quad 10^2 \quad \sin 90^\circ \ -\hat{k} \quad 12m \text{ N m } -\hat{k}$

Net torque about point O will be zero

So $\vec{\ }_1 \quad \vec{\ }_2 \quad \vec{\ }_3 \quad 0$

$4 - 3 - 12 \ m = 0$

$12m = 1$

$m \quad \frac{1}{12}$ kg

39.

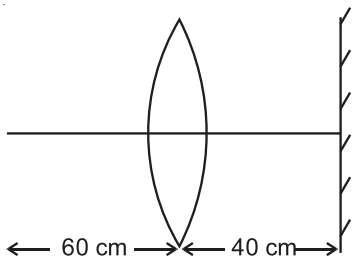

A point object is placed at a distance of 60 cm from a convex lens of focal length 30 cm. If a plane mirror were put perpendicular to the principal axis of the lens and at a distance of 40 cm from it, the final image would be formed at a distance of

(1) 30 cm from the lens, it would be a real image

(2) 30 cm from the plane mirror, it would be a virtual image

(3) 20 cm from the plane mirror, it would be a virtual image

(4) 20 cm from the lens, it would be a real image

Answer (3)

Sol. Using lens formula for first refraction from convex lens

$\frac{1}{v_1} \quad \frac{1}{u} \quad \frac{1}{f}$

$v_1 = ?, \ u = -60 \text{ cm}, \ f = 30 \text{ cm}$

$\Rightarrow \frac{1}{v_1} \quad \frac{1}{60} \quad \frac{1}{30} \Rightarrow v_1 \quad 60 \text{ cm}$

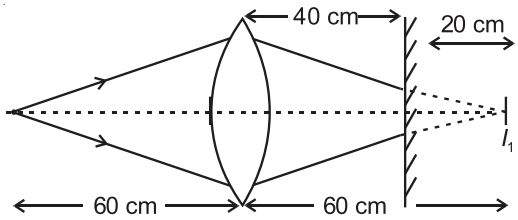

I_1 here is first image by lens

The plane mirror will produce an image at distance 20 cm to left of it.

For second refraction from convex lens,

u = –20 cm, v = ? , f = 30 cm

$\frac{1}{v} \quad \frac{1}{u} \quad \frac{1}{f} \Rightarrow \frac{1}{v} \quad \frac{1}{20} \quad \frac{1}{30}$

$\Rightarrow \frac{1}{v} \quad \frac{1}{30} - \frac{1}{20} \Rightarrow v \quad 60 \text{ cm}$

Thus the final image is virtual and at a distance, 60 – 40 = 20 cm from plane mirror.

AdmissionXpress
Career Enhancers . Future Planners . Counsellors

40. A particle of mass ' m' is projected with a velocity $v = kV_e$ ($k < 1$) from the surface of the earth.

(V_e = escape velocity)

The maximum height above the surface reached by the particle is

(1) $R\left(\frac{k}{1 \quad k}\right)^2$ (2) $\frac{R^2k}{1 \quad k}$

(3) $\frac{Rk^2}{1 \quad k^2}$ (4) $R\left(\frac{k}{1 \quad k}\right)^2$

Answer (3)

Sol. given $v = kV_e$

where, $k < 1$

Thus, $v < V_e$

From conservation of mechanical energy,

$$\frac{1}{2}mv^2 - \frac{GmM}{R} \quad \frac{GmM}{(R \quad h)}$$

$$\Rightarrow \frac{v^2}{2} \quad \frac{GM}{R} \quad \frac{(GM)}{(R \quad h)} \quad \frac{h}{R(R \quad h)}GM$$

$$\Rightarrow \frac{1}{2}k^2V_e^2 \quad \frac{GMh}{R(R \quad h)}$$

We know, $V_e \quad \sqrt{\frac{2GM}{R}}$

$$\Rightarrow \frac{1}{2}k^2\left(\frac{2GM}{R}\right) \quad \frac{GMh}{R(R \quad h)}$$

$$k^2 \quad \frac{h}{(R \quad h)}$$

$Rk^2 + hk^2 = h$

$Rk^2 = h(1 - k^2)$

$$h \quad \frac{Rk^2}{(1 \quad k^2)}$$

41. A ball of mass 0.15 kg is dropped from a height 10 m, strikes the ground and rebounds to the same height. The magnitude of impulse imparted to the ball is ($g = 10\ m/s^2$) nearly

(1) 4.2 kg m/s (2) 2.1 kg m/s

(3) 1.4 kg m/s (4) 0 kg m/s

Answer (1)

Sol. Given that :

Mass of ball = 0.15 kg

Height from which ball is dropped = 10 m

Impulse, $\vec{I}$ = Change in linear momentum = $\vec{P}$

$\vec{P_f} \quad \vec{P_i}$

Velocity of ball at ground $v \quad \sqrt{2gh}$

$\sqrt{2 \quad 10 \quad 10} \quad 10\sqrt{2}$ m/s

$\vec{I} \quad 0.15 \quad 10\sqrt{2} \quad \hat{j} \quad 0.15 \quad 10\sqrt{2} \quad \hat{j}$

$\vec{I} \quad 2 \quad 0.15 \quad 10\sqrt{2} \quad \hat{j} \quad 4.2 \quad \hat{j}$

magnitude of impulse = 4.2 kg m/s

42. Twenty seven drops of same size are charged at 220 V each. They combine to form a bigger drop. Calculate the potential of the bigger drop.

(1) 1320 V (2) 1520 V

(3) 1980 V (4) 660 V

Answer (3)

Sol. Electric potential due to a charged sphere $\frac{kQ}{R}$

$k = 9 \times 10^9\ N\text{–}m^2/C^2$

Q : charge on sphere

R : Radius of sphere

Let charge and radius of smaller drop is q and r respectively

For smaller drop, $V \quad \frac{kq}{r} \quad 220$ V

Let R be radius of bigger drop,

As volume remains the same

$$\left(\frac{4}{3} \quad r^3\right) \quad 27 \quad \frac{4}{3} \quad R^3$$

$$\Rightarrow R \quad \sqrt[3]{27}\,r \quad 3r$$

Now, using charge conservation,

$Q = 27\,q$

$$V_{\text{big drop}} \quad \frac{kQ}{R} \quad \frac{k(27q)}{3r} \quad 9\left(\frac{kq}{r}\right)$$

$= 9 \times 220 = 1980$ V

Admission Xpress
Career Enhancers . Future Planners . Counsellors

43. Two conducting circular loops of radii R_1 and R_2 are placed in the same plane with their centres coinciding. If $R_1 >> R_2$, the mutual inductance M between them will be directly proportional to

(1) $\frac{R_2}{R_1}$ (2) $\frac{R_1^2}{R_2}$

(3) $\frac{R_2^2}{R_1}$ (4) $\frac{R_1}{R_2}$

Answer (3)

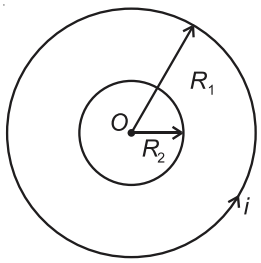

Sol. Two concentric coils are of radius R_1 and R_2 as shown

Let current in outer loop be i

Magnetic field at centre $B \quad \frac{_0 i}{2R_1}$

Magnetic flux through inner coil $B \quad R_2^2$

$\frac{_0 i}{2R_1} \quad R_2^2$

$\frac{_0 i}{2} \quad \frac{R_2^2}{R_1}$

as per definition, = Mi

$\Rightarrow M \quad \left(\frac{_0}{2}\right)\frac{R_2^2}{R_1}$

$M \quad \frac{R_2^2}{R_1}$

44. A series LCR circuit containing 5.0 H inductor, 80 F capacitor and 40 resistor is connected to 230 V variable frequency ac source. The angular frequencies of the source at which power transferred to the circuit is half the power at the resonant angular frequency are likely to be

(1) 50 rad/s and 25 rad/s

(2) 46 rad/s and 54 rad/s

(3) 42 rad/s and 58 rad/s

(4) 25 rad/s and 75 rad/s

Answer (2)

Sol. The resonance frequency of LCR series circuit is

given as $_0 \quad \frac{1}{\sqrt{LC}} \quad \frac{1}{\sqrt{5 \quad 80 \quad 10^{-6}}} = 50$ rad/s

Now half power frequencies are given as

$_0 \quad \frac{R}{2L}$

i.e. $_L \quad 50 \quad \frac{40}{2 \quad 5} \quad 46$ rad/s

$_H \quad 50 \quad \frac{40}{2 \quad 5} \quad 54$ rad/s

45.

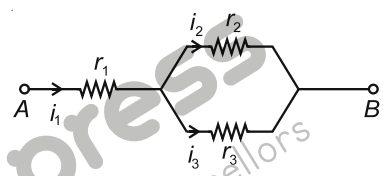

Three resistors having resistances r_1, r_2 and r_3 are connected as shown in the given circuit. The ratio $\frac{i_3}{i_1}$ of currents in terms of resistances used in the circuit is

(1) $\frac{r_2}{r_2 \quad r_3}$ (2) $\frac{r_1}{r_1 \quad r_2}$

(3) $\frac{r_2}{r_1 \quad r_3}$ (4) $\frac{r_1}{r_2 \quad r_3}$

Answer (1)

Sol.

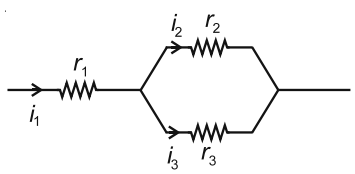

In parallel combination of resistances r_2 and r_3, potential difference will be equal across both resistance.

So, $i_2 r_2 \quad i_3 r_3 \Rightarrow i_2 \quad \frac{i_3 r_3}{r_2}$ ...(1)

As per Kirchhoff's first law

$i_1 = i_2 + i_3$

$\Rightarrow i_1 \quad \left(\frac{r_3}{r_2} \quad 1\right) i_3$ (from equation 1)

$\Rightarrow \frac{i_3}{i_1} \quad \frac{r_2}{r_2 \quad r_3}$

AdmissionXpress
Career Enhancers . Future Planners . Counsellors

46. A car starts from rest and accelerates at 5 m/s ^{2}. At t = 4 s, a ball is dropped out of a window by a person sitting in the car. What is the velocity and acceleration of the ball at t = 6 s?

(Take g = 10 m/s ^{2})

(1) 20 m/s, 0 (2) 20 $\sqrt{2}$ m/s, 0

(3) 20 $\sqrt{2}$ m/s, 10 m/s ^{2} (4) 20 m/s, 5 m/s ^{2}

Answer (3)

Sol. Initial velocity of car = 0

Acceleration of car = 5 m/s ^{2}

Velocity of car at t = 4 s; v = u + at

v = 0 + 5 × 4 = 20 ms $^{-1}$

At t = 4 s, A ball is dropped out of a window so velocity of ball at this instant is 20 ms $^{-1}$ along horizontal.

After 2 seconds of motion :

Horizontal velocity of ball = 20 ms $^{-1}$ ($a_x = 0$)

Vertical velocity of ball (v_y) = $u_y + a_y t$

$v_y = 0 + 10 \times 2 = 20$ ms $^{-1}$ ($a_y = g = 10$ m/s ^{2})

So magnitude of velocity of ball

$$(v) = \sqrt{v_x^2 \quad v_y^2} \quad 20\sqrt{2} \text{ m/s}$$

Acceleration of ball at t = 6 s is g = 10 m/s ^{2}

As ball is under free fall.

47. In the product

$$\vec{F} \quad q\,\vec{v} \quad \vec{B}$$

$$q\vec{v} \quad B\hat{i} \quad B\hat{j} \quad B_0\hat{k}$$

For q 1 and $\vec{v}$ $2\hat{i}$ $4\hat{j}$ $6\hat{k}$ and

$\vec{F}$ $4\hat{i} - 20\hat{j}$ $12\hat{k}$

What will be the complete expression for $\vec{B}$?

(1) $-6\hat{i} - 6\hat{j}$ $8\hat{k}$ (2) $8\hat{i}$ $8\hat{j}$ $6\hat{k}$

(3) $6\hat{i}$ $6\hat{j}$ $8\hat{k}$ (4) $-8\hat{i} - 8\hat{j}$ $6\hat{k}$

Answer (1)

Sol. $\vec{F}$ $q(\vec{v}$ $\vec{B})$

$$q\vec{v} \quad B\hat{i} \quad B\hat{j} \quad B_0\hat{k}$$

Given, q 1 $\vec{v}$ $2\hat{i}$ $4\hat{j}$ $6\hat{k}$ and

$\vec{F}$ $4\hat{i} - 20\hat{j}$ $12\hat{k}$

$$\Rightarrow \quad 4\hat{i} - 20\hat{j} \quad 12\hat{k} \quad 1\left[\,2\hat{i} \quad 4\hat{j} \quad 6\hat{k} \quad B\hat{i} \quad B\hat{j} \quad B_0\hat{k}\,\right]$$

Thus, calculating values of RHS,

$$\begin{vmatrix} \hat{i} & \hat{j} & \hat{k} \\ 2 & 4 & 6 \\ B & B & B_0 \end{vmatrix}$$

$$\Rightarrow \quad i(4B_0 \quad 6B) - j(2B_0 - 6B) \quad \hat{k}(2B - 4B)$$

Comparing L.H.S and R.H.S,

$4B_0 - 6B = 4 \qquad 2B_0 - 3B = 2$ ...(1)

$-(2B_0 - 6B) = -20 \qquad B_0 - 3B = 10$ ...(2)

$2B - 4B = 12 \qquad B = -6$ ...(3)

From (2) and (3)

$B = -6$ and $B_0 = -8$

Hence, $\vec{B}$ $-6\hat{i}$ $6\hat{j}$ $8\hat{k}$

48. From a circular ring of mass ' M' and radius ' R' an arc corresponding to a 90° sector is removed. The moment of inertia of the remaining part of the ring about an axis passing through the centre of the ring and perpendicular to the plane of the ring is ' K' times 'MR ^{2}'. Then the value of ' K' is

(1) $\frac{7}{8}$ (2) $\frac{1}{4}$

(3) $\frac{1}{8}$ (4) $\frac{3}{4}$

Answer (4)

Sol. Given that,

Mass of Ring = M; Radius of Ring = R

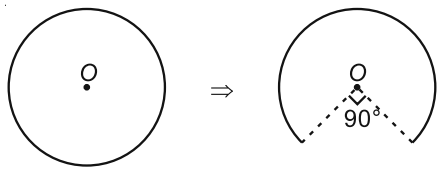

Now 90° arc is removed from circular ring, then

mass removed = $\frac{M}{4}$

Mass of remaining portion = $\frac{3M}{4}$

Moment of inertia of remaining part $\int dmr^2$

$$I \quad R^2\int dm \qquad (\quad r \quad R)$$

$I \quad \frac{3MR^2}{4}$. So the value of K is $\frac{3}{4}$

Admission Xpress
Career Enhancers . Future Planners . Counsellors

49. A particle moving in a circle of radius R with a uniform speed takes a time T to complete one revolution. If this particle were projected with the same speed at an angle ' ' to the horizontal, the maximum height attained by it equals 4 R. The angle of projection, , is then given by :

(1) $\cos^{1}\left(\frac{{}^{2}R}{gT^{2}}\right)^{1/2}$

(2) $\sin^{1}\left(\frac{{}^{2}R}{gT^{2}}\right)^{1/2}$

(3) $\sin^{1}\left(\frac{2gT^{2}}{{}^{2}R}\right)^{1/2}$

(4) $\cos^{1}\left(\frac{gT^{2}}{{}^{2}R}\right)^{1/2}$

Answer (3)

Sol. To complete a circular path of radius R, time period is T.

so speed of particle (U) = $\frac{2\ R}{T}$ .....(1)

Now the particle is projected with same speed at angle to horizontal.

So Maximum Height $H \quad \frac{U^{2}\sin^{2}}{2g}$

Given that : H = 4 R

$\Rightarrow \frac{U^{2}\sin^{2}}{2g} \quad 4R$

$\Rightarrow \sin^{2} \quad \frac{8gR}{U^{2}}$ ...(2)

$\Rightarrow \sin^{2} \quad \frac{8gRT^{2}}{4\ {}^{2}R^{2}} \quad \frac{2gT^{2}}{{}^{2}R}$ (using equation 1)

$\Rightarrow \quad \sin^{1}\left(\frac{2gT^{2}}{{}^{2}R}\right)^{1/2}$

50.

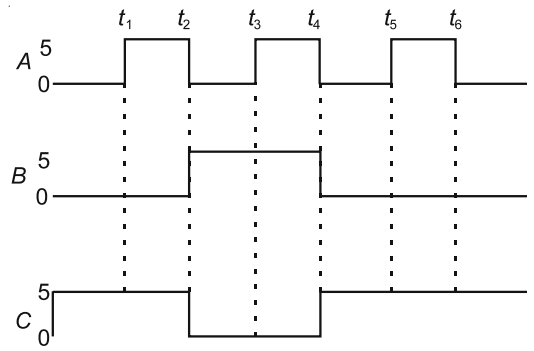

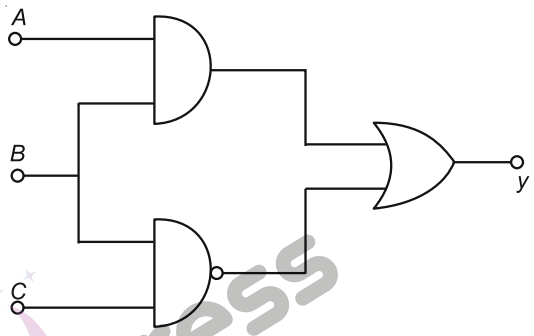

For the given circuit, the input digital signals are applied at the terminals A, B and C. What would be the output at the terminal y?

(1)
(2)
(3)
(4)

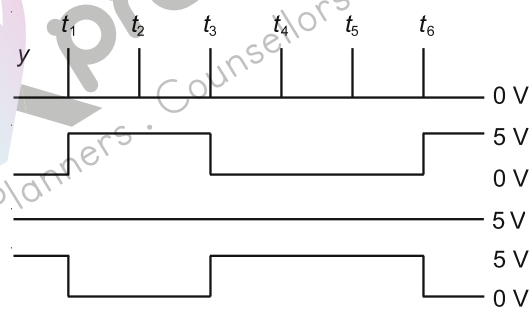

Answer (3)

Sol. Output of combination of logic gates is given as

$y \quad A\ B \quad \overline{B\ C}$

	Input Signals					Output Signal
Time duration	A	B	C	AB	$\overline{B\cdot C}$	$y = A\cdot B + \overline{B\cdot C}$
0 - t_1	0	0	1	0	1	1
t_1 - t_2	1	0	1	0	1	1
t_2 - t_3	0	1	0	0	1	1
t_3 - t_4	1	1	0	1	1	1
t_4 - t_5	0	0	1	0	1	1
t_5 - t_6	1	0	1	0	1	1
t_6 - t_7	0	0	1	0	1	1

So the output y is high (1) that is v_0 = 5 V

AdmissionXpress
Career Enhancers . Future Planners . Counsellors

CHEMISTRY

SECTION - A

51. Choose the correct option for graphical representation of Boyle's law, which shows a graph of pressure vs. volume of a gas at different temperatures :

(1)
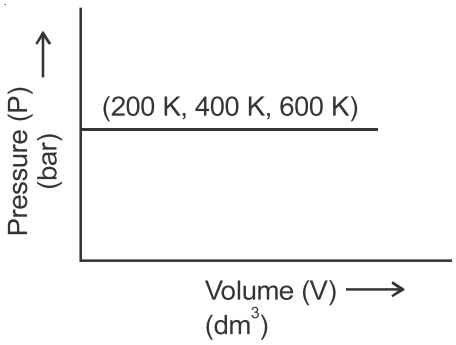

(2)
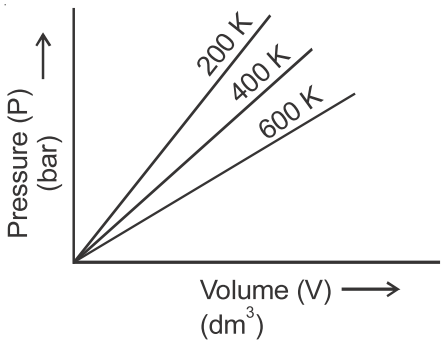

(3)
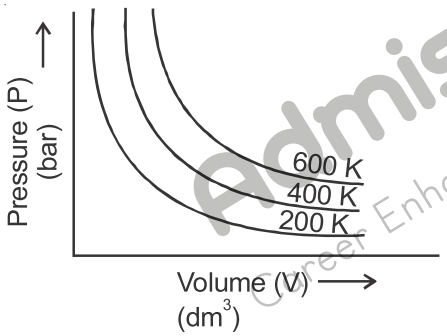

(4)
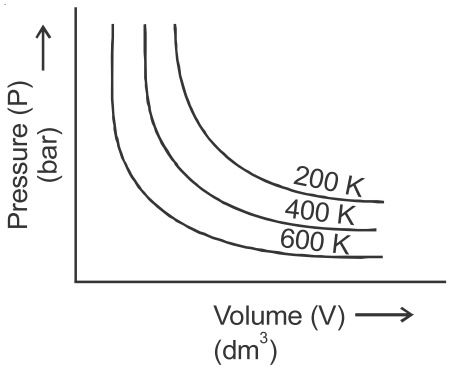

Answer (3)

Sol. According to Boyle's law

$$P \quad \frac{1}{V} \Rightarrow P \quad \frac{k}{V} \Rightarrow PV \quad k$$

where k is proportionality constant and equal to nRT.

Graph between P vs. V should be rectangular hyperbola and product of PV increases with increase in temperature.

52. The molar conductance of NaCl, HCl and CH_3COONa at infinite dilution are 126.45, 426.16 and 91.0 S cm ^{2} mol^{-1} respectively. The molar conductance of CH_3COOH at infinite dilution is. Choose the right option for your answer.

(1) 390.71 S cm ^{2} mol^{-1}

(2) 698.28 S cm ^{2} mol^{-1}

(3) 540.48 S cm ^{2} mol^{-1}

(4) 201.28 S cm ^{2} mol^{-1}

Answer (1)

Sol. According to Kohlrausch law of independent migration of ions.

$$^{o}_{m}(CH_3COOH)$$

$$= \quad ^{o}_{m}(CH_3COONa) \quad ^{o}_{m}(HCl) \quad ^{o}_{m}(NaCl)$$

$$= 91.0 \text{ S cm}^2 \text{ mol}^{-1} + 426.16 \text{ S cm}^2 \text{ mol}^{-1} - 126.45 \text{ S cm}^2 \text{ mol}^{-1}$$

$$= 390.71 \text{ S cm}^2 \text{ mol}^{-1}$$

53. Ethylene diaminetetraacetate (EDTA) ion is :

(1) Unidentate ligand

(2) Bidentate ligand with two "N" donor atoms

(3) Tridentate ligand with three "N" donor atoms

(4) Hexadentate ligand with four "O" and two "N" donor atoms

Answer (4)

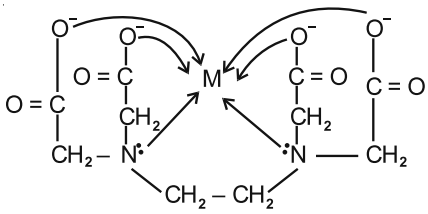

Sol. Ethylene diaminetetraacetate (EDTA) ion is a hexadented ligand having four donor oxygen atoms and two donor nitrogen atoms

AdmissionXpress
Career Enhancers . Future Planners . Counsellors

54. The RBC deficiency is deficiency disease of :

(1) Vitamin B_6 (2) Vitamin B_1

(3) Vitamin B_2 (4) Vitamin B_{12}

Answer (4)

Sol.
- Deficiency of vitamin B_2 (Riboflavin) causes cheilosis, digestive disorders and burning sensation of the skin.
- Deficiency of vitamin B_{12} causes Pernicious anaemia which is RBC deficiency in haemoglobin.
- Deficiency of vitamin B_6 (Pyridoxine) causes Convulsions.
- Deficiency of vitamin B_1 (Thiamine) causes Beri-Beri (loss of appetite and retarded growth).

55. BF_3 is planar and electron deficient compound. Hybridization and number of electrons around the central atom, respectively are :

(1) sp^3 and 6

(2) sp^2 and 6

(3) sp^2 and 8

(4) sp^3 and 4

Answer (2)

Sol.

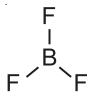

- Number of electrons around boron atom is 6.
- Hybridization of B is sp^2.
- Shape is trigonal planar.

56. The correct structure of 2, 6-Dimethyl-dec-4-ene is

(1) 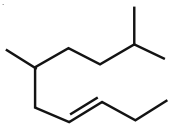

(2) 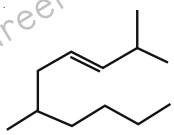

(3) 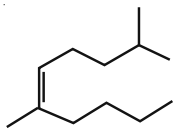

(4) 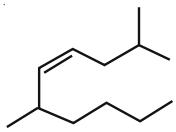

Answer (4)

Sol.

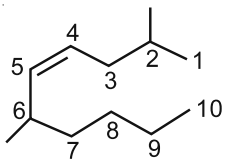

2, 6-Dimethyldec-4-ene

57. The incorrect statement among the following is :

(1) Most of the trivalent Lanthanoid ions are colorless in the solid state

(2) Lanthanoids are good conductors of heat and electricity

(3) Actinoids are highly reactive metals, especially when finely divided.

(4) Actinoid contraction is greater for element to element than lanthanoid contraction

Answer (1)

Sol.
- Actinoids are highly reactive metals, especially when finely divided
- Actinoid contraction is greater from element to element than lanthanoid contraction resulting from poor shielding by 5f electrons
- Many trivalent lanthanoids ions are coloured both in the solid state and in aqueous solutions.
- Lanthanoids have typical metallic structure and are good conductors of heat and electricity

58. Tritium, a radioactive isotope of hydrogen, emits which of the following particles?

(1) Alpha ( )

(2) Gamma ( )

(3) Neutron (n)

(4) Beta ($^-$)

Answer (4)

Sol. Hydrogen has three isotopes : protium, ^1_1H deuterium, ^2_1H or D and tritium ^3_1H or T. Of these isotopes, only tritium is radioactive and emits low energy $^-$ particles ($t_{1/2}$, 12.33 years).

59. For a reaction A B, enthalpy of reaction is -4.2 kJ mol^{-1} and enthalpy of activation is 9.6 kJ mol^{-1}. The correct potential energy profile for the reaction is shown in option.

(1) 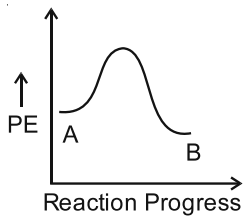

(2) 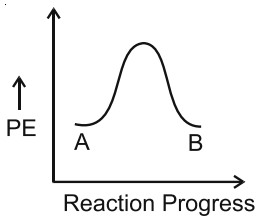

(3) 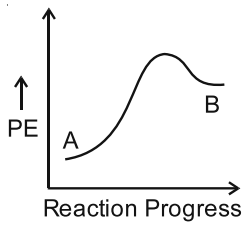

(4) 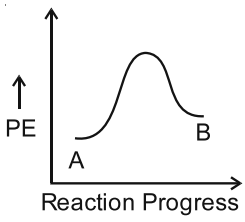

Answer (1)

AdmissionXpress
Career Enhancers . Future Planners . Counsellors

Sol.
- $H_{rxn} = (E_a)_f - (E_a)_b$

  $-4.2 = (E_a)_f - (E_a)_b$

  $-4.2 = 9.6 - (E_a)_b$

  $(E_a)_b = 9.6 + 4.2 = 13.8 \text{ kJ mol}^{-1}$
- Since reaction is exothermic, so possible graph is (1) only.
- Also $(E_a)_f < (E_a)_b$, so answer is option (1).

60. Right option for the number of tetrahedral and octahedral voids in hexagonal primitive unit cell are :

(1) 6, 12

(2) 2, 1

(3) 12, 6

(4) 8, 4

Answer (3)

Sol.
- Number of octahedral and tetrahedral voids formed by N closed packed atoms are N and 2N respectively.
- Each hexagonal unit cell contains 6 atoms therefore, number of tetrahedral and octahedral voids are 12 and 6 respectively.

61. The compound which shows metamerism is :

(1) C_3H_8O

(2) C_3H_6O

(3) $C_4H_{10}O$

(4) C_5H_{12}

Answer (3)

Sol. Compounds with formula $C_4H_{10}O$ can be ethers which may exhibit metamerism. For example

$CH_3-CH_2-O-CH_2-CH_3$, $CH_3-O-CH(CH_3)-CH_3$

and $CH_3-O-CH_2-CH_2-CH_3$ are metamers as structure of alkyl chains are different around the functional group.

62. What is the IUPAC name of the organic compound formed in the following chemical reaction?

Acetone $\xrightarrow[\text{(ii) } H_2O, H^+]{\text{(i) } C_2H_5MgBr, \text{ dry Ether}}$ Product

(1) pentan-2-ol

(2) pentan-3-ol

(3) 2-methylbutan-2-ol

(4) 2-methylpropan-2-ol

Answer (3)

Sol.

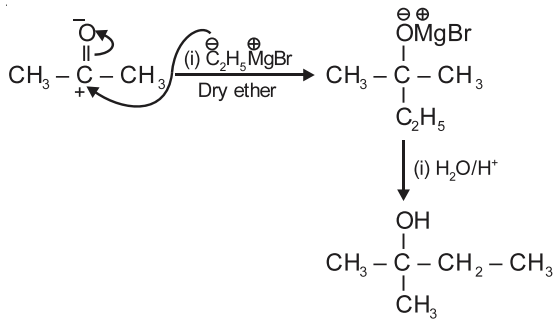

Product
(2-methylbutan-2-ol)

63. Which one of the following polymers is prepared by addition polymerisation?

(1) Nylon-66 (2) Novolac

(3) Dacron (4) Teflon

Answer (4)

Sol. Dacron, Nylon-66 and Novolac are prepared by condensation polymerisation.

Teflon is an addition polymer. Monomer of teflon is tetrafluoroethene.

$$nCF_2 = CF_2 \xrightarrow[\text{High pressure}]{\text{Catalyst}} -[CF_2 - CF_2]_n-$$

Tetrafluoroethene Teflon

64. Match List-I with List-II.

List-I	List-II
(a) PCl_5	(i) Square pyramidal
(b) SF_6	(ii) Trigonal planar
(c) BrF_5	(iii) Octahedral
(d) BF_3	(iv) Trigonal bipyramidal

Choose the correct answer from the options given below.

(1) (a)-(ii), (b)-(iii), (c)-(iv), (d)-(i)

(2) (a)-(iii), (b)-(i), (c)-(iv), (d)-(ii)

(3) (a)-(iv), (b)-(iii), (c)-(ii), (d)-(i)

(4) (a)-(iv), (b)-(iii), (c)-(i), (d)-(ii)

Answer (4)

Sol.

(a) 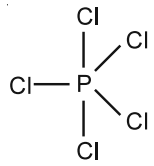

sp^3d hybridised and trigonal bipyramidal in shape

(b) 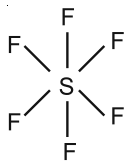

sp^3d^2 hybridised and octahedral in shape

AdmissionXpress
Career Enhancers . Future Planners . Counsellors

(c) 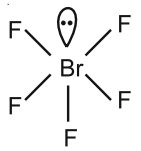

sp^3d^2 hybridised and square pyramidal in shape

(d) 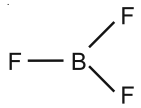

sp^2 hybridised and trigonal planar in shape

65. The pK_b of dimethylamine and pK_a of acetic acid are 3.27 and 4.77 respectively at T (K). The correct option for the pH of dimethylammonium acetate solution is :

(1) 5.50 (2) 7.75

(3) 6.25 (4) 8.50

Answer (2)

Sol. Dimethylammonium acetate is a salt of weak acid and weak base whose pH can be calculated as

$$pH = 7 + \frac{1}{2}\ pK_a - pK_b$$

$$7 \quad \frac{1}{2}\ 4.77 - 3.27$$

$= 7.75$

66. Given below are two statements :

Statement I :

Aspirin and Paracetamol belong to the class of narcotic analgesics.

Statement II :

Morphine and Heroin are non-narcotic analgesics. In the light of the above statements, choose the correct answer from the options given below.

(1) Both Statement I and Statement II are false

(2) Statement I is correct but Statement II is false

(3) Statement I is incorrect but Statement II is true.

(4) Both Statement I and Statement II are true

Answer (1)

Sol.
- Aspirin and paracetamol belong to the class of non-narcotic analgesics
- Morphine and Heroin are Narcotic analgesics

Both statement I and statement II are false

67. Dihedral angle of least stable conformer of ethane is :

(1) 180° (2) 60°

(3) 0° (4) 120°

Answer (3)

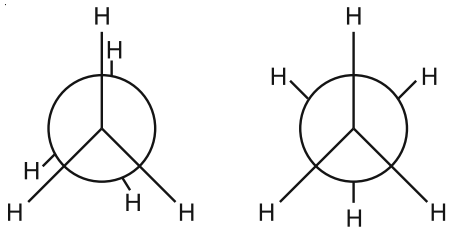

Sol. Ethane has two conformers (i) Eclipsed

(ii) Staggered

Eclipsed conformer is least stable while staggered conformer is most stable. In eclipsed conformer the dihedral angle is 0°

Eclipsed
Dihedral angle = 0°

Staggered
Dihedral angle = 60°

68. Which one among the following is the correct option for right relationship between C_P and C_V for one mole of ideal gas?

(1) $C_P - C_V = R$

(2) $C_P = RC_V$

(3) $C_V = RC_P$

(4) $C_P + C_V = R$

Answer (1)

Sol. At constant volume, $q_V = C_V\ T = \ U$

At constant pressure, $q_P = C_P\ T = \ H$

For a mole of an ideal gas,

$H = \ U + \ (PV)$

$= \ U + \ (RT)$

$= \ U + R\ \ T$

On putting the values of H and U, we have

$C_P\ T = C_V\ T + R\ \ T$

$C_P = C_V + R$

$C_P - C_V = R$

69. The following solutions were prepared by dissolving 10 g of glucose ($C_6H_{12}O_6$) in 250 ml of water (P_1), 10 g of urea (CH_4N_2O) in 250 ml of water (P_2) and 10 g of sucrose ($C_{12}H_{22}O_{11}$) in 250 ml of water (P_3). The right option for the decreasing order of osmotic pressure of these solutions is :

(1) $P_1 > P_2 > P_3$ (2) $P_2 > P_3 > P_1$

(3) $P_3 > P_1 > P_2$ (4) $P_2 > P_1 > P_3$

Answer (4)

Sol.
- Osmotic pressure ( ) = iCRT

  where C is molar concentration of the solution
- With increase in molar concentration of solution osmotic pressure increases.

AdmissionXpress
Career Enhancers . Future Planners . Counsellors

- Since, weight of all solutes and its solution volume are equal, so higher will be the molar mass of solute, smaller will be molar concentration and smaller will be the osmotic pressure.
- Order of molar mass of solute decreases as

  Sucrose > Glucose > Urea
- So, correct order of osmotic pressure of solution is $P_3 < P_1 < P_2$

70. The correct option for the number of body centred unit cells in all 14 types of Bravais lattice unit cells is :

(1) 5 (2) 2

(3) 3 (4) 7

Answer (3)

Sol.
- In 14 types of Bravais lattices, body centred unit cell is present in cubic, tetragonal and orthorhombic crystal systems.
- Hence, body centred possible variation is present in three crystal systems.

71. Zr (Z = 40) and Hf (Z = 72) have similar atomic and ionic radii because of :

(1) Diagonal relationship

(2) Lanthanoid contraction

(3) Having similar chemical properties

(4) Belonging to same group

Answer (2)

Sol.
- The cumulative effect of the contraction of the lanthanoid series, known as lanthanoid contraction, causes the radii of the members of the third transition series to be very similar to those of the corresponding members of the second series.
- The almost identical radii of Zr (160 pm) and Hf (159 pm) is a consequence of the lanthanoid contraction.

72. Which one of the following methods can be used to obtain highly pure metal which is liquid at room temperature?

(1) Chromatography (2) D istillation

(3) Zone refining (4) Electrolysis

Answer (2)

Sol. Distillation method is generally used for the purification of metals having low boiling point such as Hg, Zn etc.

73. Identify the compound that will react with Hinsberg's reagent to give a solid which dissolves in alkali.

(1) 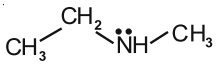

(2) 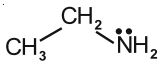

(3) 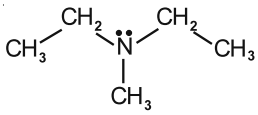

(4) 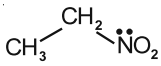

Answer (2)

Sol.
- Benzenesulphonyl chloride ($C_6H_5SO_2Cl$) is also known as Hinsberg's reagent.

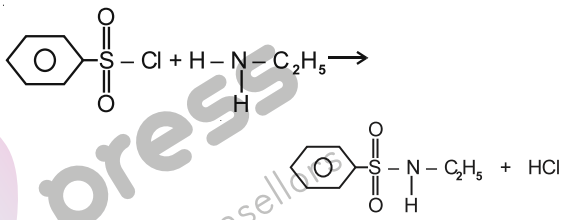

- The reaction of Hinsberg's reagent ($C_6H_5SO_2Cl$) with primary amine ($CH_3CH_2NH_2$) yields N-ethylbenzene sulphonamide.

N-Ethylbenzene sulphonamide
(Soluble in alkali)

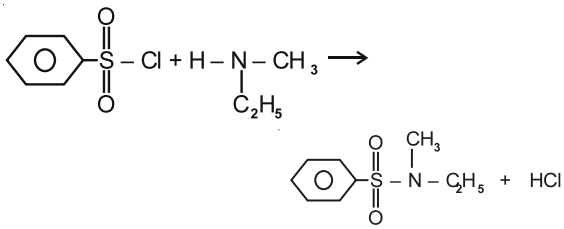

- The reaction of Hinsberg's reagent ($C_6H_5SO_2Cl$) with secondary amine ($C_2H_5NHCH_3$) gives, N-Ethyl-N-Methyl benzene sulphonamide

Insoluble in alkali due to absence of H-atom

- 3° amine do not react with Hinsberg reagent

74.

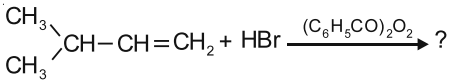

The major product of the following chemical reaction is :

(1) 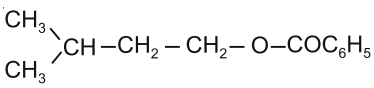

(2) 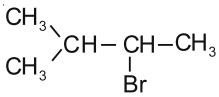

AdmissionXpress
Career Enhancers . Future Planners . Counsellors

(3) $(CH_3)_2CBr-CH_2-CH_3$

(4) $(CH_3)_2CH-CH_2-CH_2-Br$

Answer (4)

Sol.

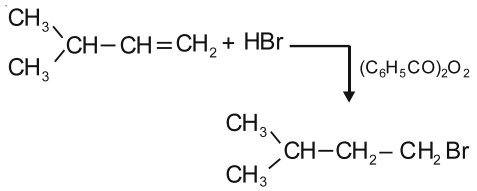

Mechanism : Peroxide effect proceeds via free radical chain mechanism.

(i)

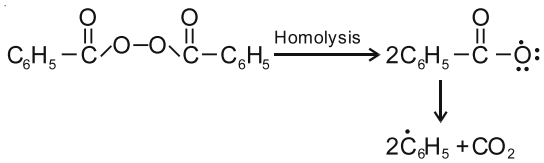

(ii)

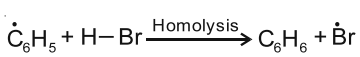

(iii)

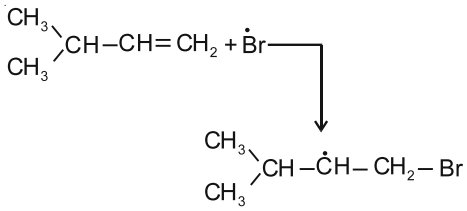

More Stable secondary free radical

(iv)

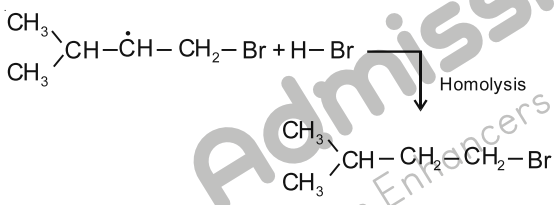

Major product

75. The right option for the statement "Tyndall effect is exhibited by", is :

(1) Glucose solution

(2) Starch solution

(3) Urea solution

(4) NaCl solution

Answer (2)

Sol.
- Tyndall effect is exhibited by colloidal solution only.
- Among the given options, Urea, NaCl and Glucose solutions are true solutions, so cannot show Tyndall effect.
- Starch solution is a colloidal solution therefore can show Tyndall effect.

76. Noble gases are named because of their inertness towards reactivity. Identify an incorrect statement about them.

(1) Noble gases have very high melting and boiling points

(2) Noble gases have weak dispersion forces

(3) Noble gases have large positive values of electron gain enthalpy

(4) Noble gases are sparingly soluble in water

Answer (1)

Sol. Noble gases have weak dispersion forces hence they have low melting and boiling points.

77. The correct sequence of bond enthalpy of 'C—X' bond is :

(1) $CH_3-F > CH_3-Cl \quad CH_3-Br > CH_3-I$

(2) $CH_3-F < CH_3-Cl \quad CH_3-Br > CH_3-I$

(3) $CH_3-Cl > CH_3-F > CH_3-Br > CH_3-I$

(4) $CH_3-F < CH_3-Cl < CH_3-Br < CH_3-I$

Answer (1)

Sol. The size of halogen atom increases from F to I hence bond length from C – F to C – I increases

Bond enthalpy from CH_3-F to CH_3-I decreases

C – X Bond	Bond dissociation enthalpies/kJ mol^{-1}
CH_3-F	452
CH_3-Cl	351
CH_3-Br	293
CH_3-I	234

78. The major product formed in dehydrohalogenation reaction of 2-Bromo pentane is Pent-2-ene. This product formation is based on?

(1) Hund's Rule (2) Hofmann Rule

(3) Huckel's Rule (4) Saytzeff's Rule

Answer (4)

Sol. Major product formed in dehydrohalogenation reaction of 2-bromopentane is pent-2-ene because according to Saytzeff's rule, in dehydrohalogenation reactions, the preferred product is that alkene which has greater number of alkyl group(s) attached to the doubly bonded carbon atoms.

Admission Xpress
Career Enhancers . Future Planners . Counsellors

$$CH_3-CH_2-CH_2-\underset{}{\overset{Br}{\overset{|}{C}}}H-CH_3 \xrightarrow{OH^-} CH_3-CH_2-CH=CH-CH_3$$

Pent-2-ene (81%)

+

$$CH_3-CH_2-CH_2-CH=CH_2$$

Pent-1-ene (19%)

79. Which of the following reactions is the metal displacement reaction? Choose the right option.

(1) $Cr_2O_3 + 2Al \quad Al_2O_3 + 2Cr$

(2) $Fe + 2HCl \quad FeCl_2 + H_2$

(3) $2Pb(NO_3)_2 \quad 2PbO + 4NO_2 + O_2$

(4) $2KClO_3 \quad 2KCl + 3O_2$

Answer (1)

Sol.
- Both reactions (3) and (4) are examples of decomposition reactions.
- Reactions (1) and (2), both are examples of displacement reactions, while reaction (1) is an example of metal displacement reaction.

80. The structures of beryllium chloride in solid state and vapour phase, are :

(1) Linear in both

(2) Dimer and Linear, respectively

(3) Chain in both

(4) Chain and dimer, respectively

Answer (4)

Sol. Beryllium chloride has a chain structure in the solid state as shown below

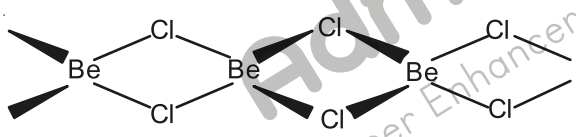

In vapour phase Beryllium chloride tends to form a chloro-bridged dimer.

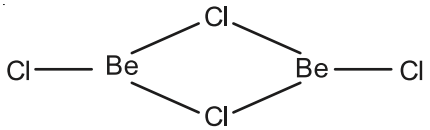

81. Among the following alkaline earth metal halides, one which is covalent and soluble in organic solvents is :

(1) Strontium chloride

(2) Magnesium chloride

(3) Beryllium chloride

(4) Calcium chloride

Answer (3)

Sol.
- Except for beryllium chloride all other chloride of alkaline earth metals are ionic in nature.
- Due to small size of Be, Beryllium chloride is essentially covalent and soluble in organic solvents.

82. Statement I : Acid strength increases in the order given as HF << HCl << HBr << HI.

Statement II : As the size of the elements F, Cl, Br, I increases down the group, the bond strength of HF, HCl, HBr and HI decreases and so the acid strength increases.

In the light of the above statements, choose the correct answer from the options given below.

(1) Both Statement I and Statement II are false

(2) Statement I is correct but statement II is false

(3) Statement I is incorrect but Statement II is true

(4) Both statement I and Statement II are true

Answer (4)

Sol. In the modern periodic table, moving down the group as the size of halogen atom increases, the H – X bond length also increases as a result the bond enthalpy decreases. Hence, The acidic strength also increases.

So, the correct order of acidic strength is

HI > HBr > HCl > HF

83. An organic compound contains 78% (by wt.) carbon and remaining percentage of hydrogen. The right option for the empirical formula of this compound is : [Atomic wt. of C is 12, H is 1]

(1) CH_2 (2) CH_3

(3) CH_4 (4) CH

Answer (2)

Sol.

Element	Mass percentage	No. of mole		Mole ratio	
C	78%	$\frac{78}{12}$	6.5	$\frac{6.5}{6.5}$	1
H	22%	$\frac{22}{1}$	22	$\frac{22}{6.5}$	$3.38 \simeq 3$

Based on above calculation, possible empirical formula is CH_3.

84. The maximum temperature that can be achieved in blast furnace is :

(1) Upto 2200 K (2) Upto 1900 K

(3) Upto 5000 K (4) Upto 1200 K

Answer (1)

Sol. Maximum temperature that can be achieved in blast furnace is upto 2200 K.

(As per NCERT text: 2170 K maximum temperature is given in the figure of blast furnace)

AdmissionXpress
Career Enhancers . Future Planners . Counsellors

85. A particular station of All India Radio, New Delhi broadcasts on a frequency of 1,368 kHz (kilohertz). The wavelength of the electromagnetic radiation emitted by the transmitter is : [speed of light $c = 3.0 \times 10^{8}\ ms^{-1}$]

(1) 219.2 m (2) 2192 m

(3) 21.92 cm (4) 219.3 m

Answer (4)

Sol. Energy of electromagnetic radiation (E)

$$= \frac{hc}{\ } \quad h$$

So, $\frac{c}{\ } \qquad \frac{c}{\ }$

$$= \frac{3 \quad 10^{8}}{1368 \quad 10^{3}} \quad 219.3\ m$$

SECTION - B

86. In which one of the following arrangements the given sequence is not strictly according to the properties indicated against it?

(1) $H_2O < H_2S < H_2Se < H_2Te$: Increasing pK_a values

(2) $NH_3 < PH_3 < AsH_3 < SbH_3$: Increasing acidic character

(3) $CO_2 < SiO_2 < SnO_2 < PbO_2$: Increasing oxidizing power

(4) $HF < HCl < HBr < HI$: Increasing acidic strength

Answer (1)

Sol. Stronger is the acid, lower is the value of pK_a. On moving down the group, bond dissociation enthalpy of hydrides of group 16 elements decreases hence acidity increases and pK_a value decreases. Correct order of pK_a value will be

$H_2O > H_2S > H_2Se > H_2Te$

87. The slope of Arrhenius plot $\left(\ln k \text{ v/s } \frac{1}{T}\right)$ of first order reaction is -5×10^{3}K. The value of E_a of the reaction is. Choose the correct option for your answer.

[Given $R = 8.314\ JK^{-1}mol^{-1}$]

(1) 83.0 kJ mol^{-1} (2) 166 kJ mol^{-1}

(3) –83 kJ mol^{-1} (4) 41.5 kJ mol^{-1}

Answer (4)

Sol. Arrhenius equation

$$k \quad Ae^{-E_a/RT}$$

$$\ln k \quad \ln A \quad \ln e^{-E_a/RT}$$

$$\ln k \quad \ln A - \frac{E_a}{R}\left(\frac{1}{T}\right) \qquad 1$$

Slope of $\ln k$ vs $\frac{1}{T}$ curve,

$$m \quad -\frac{E_a}{R}$$

$$-5 \quad 10^{3} \quad -\frac{E_a}{R}$$

$E_a = 5 \times 10^{3} \times 8.314$ J/mol

$= 41.57 \times 10^{3}$ J/mol

$\simeq 41.5$ kJ/mol

88. Which of the following molecules is non-polar in nature?

(1) CH_2O (2) $SbCl_5$

(3) NO_2 (4) $POCl_3$

Answer (2)

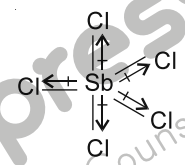

Sol. $SbCl_5$:

Net vector summation of bond moments will be zero so $SbCl_5$ is a non-polar molecule.

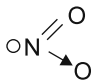

NO_2 :

⇒ polar molecule.

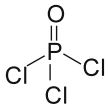

$POCl_3$:

⇒ polar molecule.

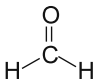

CH_2O :

⇒ polar molecule.

89. Match List-I with List-II.

List-I	List-II
(a) $[Fe(CN)_6]^{3-}$	(i) 5.92 BM
(b) $[Fe(H_2O)_6]^{3+}$	(ii) 0 BM
(c) $[Fe(CN)_6]^{4-}$	(iii) 4.90 BM
(d) $[Fe(H_2O)_6]^{2+}$	(iv) 1.73 BM

Choose the correct answer from the options given below.

(1) (a)-(ii), (b)-(iv), (c)-(iii), (d)-(i)

(2) (a)-(i), (b)-(iii), (c)-(iv), (d)-(ii)

(3) (a)-(iv), (b)-(i), (c)-(ii), (d)-(iii)

(4) (a)-(iv), (b)-(ii), (c)-(i), (d)-(iii)

Answer (3)

AdmissionXpress
Career Enhancers . Future Planners . Counsellors

Sol. Magnetic moment, $\sqrt{n(n\quad 2)}$ BM (where n = number of unpaired electrons)

Complex	No. of unpaired electron(s)	(BM)
(a) $[Fe(CN)_6]^{3-}$	1	1.73
(b) $[Fe(H_2O)_6]^{3+}$	5	5.92
(c) $[Fe(CN)_6]^{4-}$	0	0
(d) $[Fe(H_2O)_6]^{2+}$	4	4.90

90. Match List-I with List-II.

List-I	List-II
(a) $2SO_2(g) + O_2(g)$ $2SO_3(g)$	(i) Acid rain
(b) $HOCl(g)$ h $OH + Cl$	(ii) Smog
(c) $CaCO_3 + H_2SO_4$ $CaSO_4 + H_2O + CO_2$	(iii) Ozone depletion
(d) $NO_2(g)$ h $NO(g) + O(g)$	(iv) Tropospheric pollution

Choose the correct answer from the options given below.

(1) (a)-(ii), (b)-(iii), (c)-(iv), (d)-(i)

(2) (a)-(iv), (b)-(iii), (c)-(i), (d)-(ii)

(3) (a)-(iii), (b)-(ii), (c)-(iv), (d)-(i)

(4) (a)-(i), (b)-(ii), (c)-(iii), (d)-(iv)

Answer (2)

Sol.
- Tropospheric pollution: In the presence of pollutant, SO_2 cunverts into SO_3.

  $2SO_2 \quad O_2 \quad 2SO_3$
- In spring season, sunlight breaks HOCl and Cl to give chlorine radicals. 2

  $HOCl \quad h \quad OH\ g \quad Cl\ g$

  These chlorine radicals deplete ozone layer
- High level of sulphur causes acid rain which reacts with marble and causes discolouring and disfiguring

  $CaCO_3 \quad H_2SO_4 \quad CaSO_4 \quad H_2O \quad CO_2$
- A chain reaction occurs from interaction of NO with sunlight in which NO is converted to NO which absorb energy from sunlight and breaks into NO and O, which causes photochemical smong. 2

  $NO_2\ g \quad h \quad NO\ g \quad O\ g$

91. Match List-I with List-II

List-I	List-II
(a) 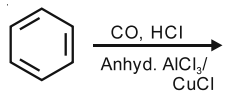	(i) Hell-Volhard-Zelinsky reaction
(b) $R-\overset{O}{\overset{\|\|}{C}}-CH_3 + NaOX \longrightarrow$	(ii) Gattermann-Koch reaction
(c) $R-CH_2-OH + R\ COOH \xrightarrow{Conc.\ H_2SO_4}$	(iii) Haloform reaction
(d) $R-CH_2COOH \xrightarrow[(ii)\ H_2O]{(i)\ X_2/Red\ P}$	(iv) Esterification

Choose the correct answer from the options given below.

(1) (a) - (iii), (b) - (ii), (c) - (i), (d) - (iv)

(2) (a) - (i), (b) - (iv), (c) - (iii), (d) - (ii)

(3) (a) - (ii), (b) - (iii), (c) - (iv), (d) - (i)

(4) (a) - (iv), (b) - (i), (c) - (ii), (d) - (iii)

Answer (3)

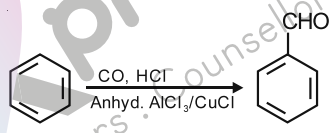

Sol. Gattermann-Koch reaction:

Haloform reaction:

$$R-\overset{O}{\overset{\|\|}{C}}-CH_3 + NaOX \longrightarrow R-\overset{O}{\overset{\|\|}{C}}ONa + CHX_3$$

Esterification:

$$R-CH_2-OH + R-\overset{O}{\overset{\|\|}{C}}-OH \xrightarrow[H_2SO_4]{Conc.} R-\overset{O}{\overset{\|\|}{C}}-OCH_2-R$$

Hell-Volhard-Zelinsky reaction:

$$R-CH_2COOH \xrightarrow[(ii)\ H_2O]{(i)\ X_2/Red\ P} R-\overset{X}{\overset{|}{C}H}-COOH$$

92. For irreversible expansion of an ideal gas under isothermal condition, the correct option is:

(1) $U \quad 0, \quad S_{total} \quad 0$

(2) $U = 0, \quad S_{total} \quad 0$

(3) $U \quad 0, \quad S_{total} = 0$

(4) $U = 0, \quad S_{total} = 0$

Answer (2)

Sol.
- For a spontaneous process, $S_{total} > 0$ and since irreversible process is always spontaneous therefore $S_{total} > 0$.
- Since $U = nC_V\ T$ and $T = 0$ for isothermal process therefore $U = 0$.

Admission Xpress
Career Enhancers . Future Planners . Counsellors

93. The correct option for the value of vapour pressure of a solution at 45°C with benzene to octane in molar ratio 3 : 2 is :

[At 45°C vapour pressure of benzene is 280 mm Hg and that of octane is 420 mm Hg. Assume Ideal gas]

(1) 168 mm of Hg

(2) 336 mm of Hg

(3) 350 mm of Hg

(4) 160 mm of Hg

Answer (2)

Sol. Given : $n_{C_6H_6} : n_{C_8H_{18}}$ 3 : 2

So, C_6H_6 $\frac{3}{5}$, C_8H_{18} $\frac{2}{5}$

p_s $p^o_{C_6H_6}$ C_6H_6 $p^o_{C_8H_{18}}$ C_8H_{18}

280 $\frac{3}{5}$ 420 $\frac{2}{5}$

168 168

= 336 mm of Hg

94. $CH_3CH_2COO^-Na^+ \xrightarrow[\text{Heat}]{\text{NaOH, +?}} CH_3CH_3 + Na_2CO_3$.

Consider the above reaction and identify the missing reagent/chemical.

(1) Red Phosphorus (2) CaO

(3) DIBAL-H (4) B_2H_6

Answer (2)

Sol. Alkane is produced by heating sodium salt of carboxylic acid with sodalime (NaOH and CaO in the ratio of 3 : 1)

$CH_3CH_2COO\ Na \xrightarrow[\text{Heat}]{\text{NaOH CaO}} CH_3CH_3 \quad Na_2CO_3$

95.

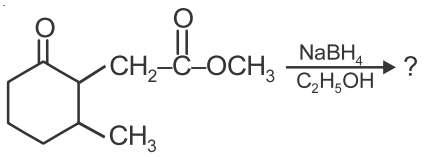

The product formed in the following chemical reaction is:

(1) 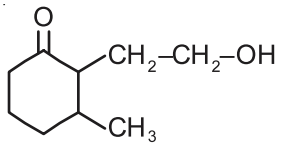

(2) 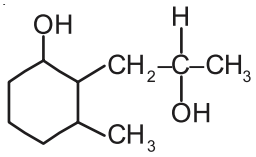

(3) 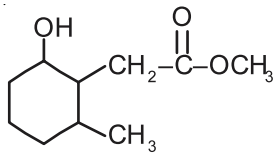

(4) 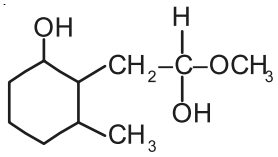

Answer (3)

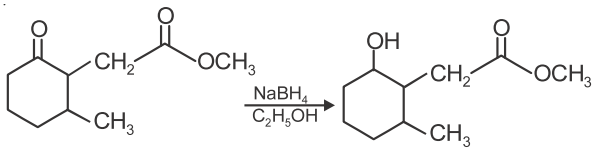

Sol. $NaBH_4$ is a reducing agent. If reduces carbonyl group into alcohols but does not reduce esters.

96. The molar conductivity of 0.007 M acetic acid is 20 S cm ^{2} mol^{-1}. What is the dissociation constant of acetic acid? Choose the correct option.

$\left[\begin{array}{ll} H^+ & 350\ S\ cm^2\ mol^{1} \\ CH_3COO & 50\ S\ cm^2\ mol^{1} \end{array} \right]$

(1) 2.50 10 ^{4} mol L ^{1}

(2) 1.75 10 ^{5} mol L ^{1}

(3) 2.50 10 ^{5} mol L ^{1}

(4) 1.75 10 ^{4} mol L ^{1}

Answer (2)

Sol. $_m$ 20 S cm^2 mol ^{1}

$^o_m\ CH_3COOH$ $^o_{CH_3COO}$ $^o_m\ H$

50 350 400 S cm^2 mol ^{1}

$\frac{_m}{^o_m}$ $\frac{20}{400}$ $\frac{1}{20}$

K_a $\frac{C^2}{1} \simeq C^2$ 7 10 ^{3} $\left(\frac{1}{20}\right)^2$

7 10 ^{3} $\frac{1}{4}$ 10 ^{2}

1.75 10 ^{5} mol L ^{1}

Admission Xpress
Career Enhancers . Future Planners . Counsellors

97. Choose the correct option for the total pressure (in atm.) in a mixture of 4 g O_2 and 2 g H_2 confined in a total volume of one litre at 0°C is :

[Given R = 0.082 L atm $mol^{-1}K^{-1}$, T = 273 K]

(1) 2.602

(2) 25.18

(3) 26.02

(4) 2.518

Answer (2)

Sol. $n_{O_2} \quad \frac{4}{32} \quad \frac{1}{8}$

$n_{H_2} \quad \frac{2}{2} \quad 1$

$n_t \quad \frac{1}{8} \quad 1 \quad \frac{9}{8}$

$P_tV \quad n_t RT$

$P_t \quad \frac{\frac{9}{8} \quad 0.082 \quad 273}{1} \quad 25.18 \text{ atm}$

98. From the following pairs of ions which one is not an iso-electronic pair?

(1) Na^+, Mg^{2+}

(2) Mn^{2+}, Fe^{3+}

(3) Fe^{2+}, Mn^{2+}

(4) O^{2-}, F^-

Answer (3)

Sol. Isoelectronic species have some number ofelectrons.

Species	Number of electrons
Fe^{2+}	26 – 2 = 24
Mn^{2+}	25 – 2 = 23
O^{2-}	8 + 2 = 10
F^-	9 + 1 = 10
Na^+	11 – 1 = 10
Mg^{2+}	12 – 2 = 10
Fe^{3+}	26 – 3 = 23

99.

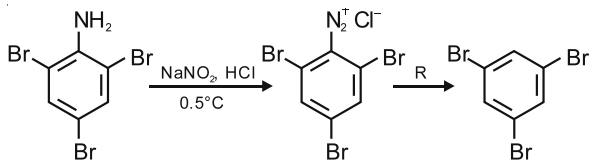

The reagent 'R' in the given sequence of chemical reaction is:

(1) CH_3CH_2OH

(2) HI

(3) CuCN/KCN

(4) H_2O

Answer (1)

Sol.

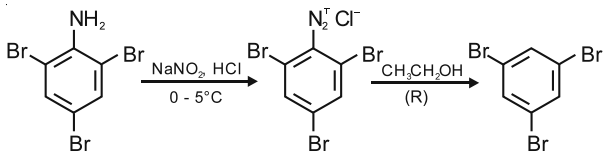

Reagent R is C_2H_5OH with diazonium salt.

100.

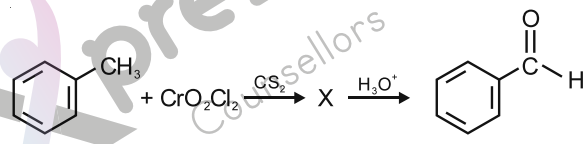

The intermediate compound 'X' in the following chemical reaction is:

(1) 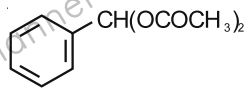

(2) 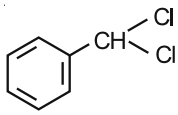

(3) 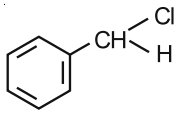

(4) 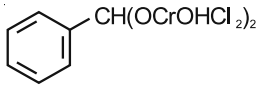

Answer (4)

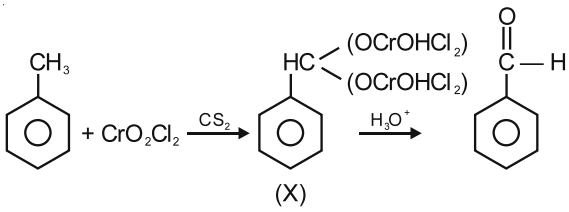

Sol. Etard's reaction

AdmissionXpress
Career Enhancers . Future Planners . Counsellors

BOTANY

SECTION - A

101. Match List-I with List-II.

	List-I		List-II
(a)	Cohesion	(i)	More attraction in liquid phase
(b)	Adhesion	(ii)	Mutual attraction among water molecules
(c)	Surface tension	(iii)	Water loss in liquid phase
(d)	Guttation	(iv)	Attraction towards polar surfaces

Choose the correct answer from the options given below.

	(a)	(b)	(c)	(d)
(1)	(iv)	(iii)	(ii)	(i)
(2)	(iii)	(i)	(iv)	(ii)
(3)	(ii)	(i)	(iv)	(iii)
(4)	(ii)	(iv)	(i)	(iii)

Answer (4)

Sol. (a) Cohesion is mutual attraction among water molecules.

(b) Adhesion is attraction towards polar surfaces.

(c) Surface tension explains water molecules are more attracted in liquid phase than gaseous phase.

(d) Guttation is loss of water is liquid form from the leaf margins.

102. When gene targetting involving gene amplification is attempted in an individual's tissue to treat disease, it is known as :

(1) Gene therapy

(2) Molecular diagnosis

(3) Safety testing

(4) Biopiracy

Answer (1)

Sol. The correct option is (1)

Gene therapy is a collection of methods that allows correction of a gene defect that has been diagnosed in a child/embryo.

Biopiracy is the term used to refer to the use of bio-resources by multinational companies and other organisations without proper authorisation from the countries and people concerned without compensatory payment.

Molecular diagnosis refers to the act or process of determining the nature and cause of a disease.

103. Which of the following stages of meiosis involves division of centromere?

(1) Metaphase II (2) Anaphase II

(3) Telophase II (4) Metaphase I

Answer (2)

Sol. Division of centromere occurs in anaphase II.

Telophase II is the last stage of meiosis II. During this phase, the chromatids reach the poles and start uncoiling.

Chromosomes form two parallel plates in metaphase I and one plate in metaphase II.

104. W hich of the following is an incorrect statement?

(1) Microbodies are present both in plant and animal cells

(2) The perinuclear space forms a barrier between the materials present inside the nucleus and that of the cytoplasm

(3) Nuclear pores act as passages for proteins and RNA molecules in both directions between nucleus and cytoplasm

(4) Mature sieve tube elements possess a conspicuous nucleus and usual cytoplasmic organelles

Answer (4)

Sol. A mature sieve tube elements possess a peripheral cytoplasm and a large central vacuole but lacks a nucleus.

Rest of other statements are correct.

105. Amensalism can be represented as:

(1) Species A (+); Species B (+)

(2) Species A (–); Species B (–)

(3) Species A (+); Species B (0)

(4) Species A (–); Species B (0)

Answer (4)

AdmissionXpress
Career Enhancers . Future Planners . Counsellors

Sol.
- Amensalism is an interaction between two organisms of different species in which one species inhibits the growth of other species by secreting certain chemicals. The first species is neither get benefited nor harmed.
- (+) : (0) interaction is observed in commensalism
- (+) : (+) interaction is observed in mutualism.
- (–) : (–) interaction is seen in competition

106. The amount of nutrients, such as carbon, nitrogen, phosphorus and calcium present in the soil at any given time, is referred as :

(1) Climax community

(2) Standing state

(3) Standing crop

(4) Climax

Answer (2)

Sol. Amount of all the inorganic substances or nutrients, such as carbon, nitrogen, phosphorus and calcium present in soil at any given time, is referred as standing state.

Amount of living material present in different trophic levels at a given time, is referred as standing crop.

Climax community is the last community in biotic succession which is relatively stable and is in near equilibrium with the environment of that area.

107. Which of the following are not secondary metabolites in plants?

(1) Amino acids, glucose

(2) Vinblastin, curcumin

(3) Rubber, gums

(4) Morphine, codeine

Answer (1)

Sol. The correct option is (1)

- Amino acids and glucose are included under the category of primary metabolites as they have identifiable functions and play known roles in normal physiological processes.
- Rubber, gums, morphine, codeine, vinblastin and curcumin are included under the category of secondary metabolites as their role or functions in host organisms is not known yet. However, many of them are useful to human welfare.

108. In the equation GPP – R = NPP

R represents :

(1) Retardation factor

(2) Environmental factor

(3) Respiration losses

(4) Radiant energy

Answer (3)

Sol. In the equation,

GPP – R = NPP

R refers to respiratory loss

GPP is gross primary productivity

NPP is net primary productivity

109. Match List-I with List-II.

	List-I		List-II
(a)	Lenticels	(i)	Phellogen
(b)	Cork cambium	(ii)	Suberin deposition
(c)	Secondary cortex	(iii)	Exchange of gases
(d)	Cork	(iv)	Phelloderm

Choose the correct answer from the options given below.

	(a)	(b)	(c)	(d)
(1)	(iii)	(i)	(iv)	(ii)
(2)	(ii)	(iii)	(iv)	(i)
(3)	(iv)	(ii)	(i)	(iii)
(4)	(iv)	(i)	(iii)	(ii)

Answer (1)

Sol. Lenticels are meant for exchange of gases.

Phellogen is also known as cork cambium.

Phelloderm is also called secondary cortex because it is the cortex that develops during secondary growth.

Cork has deposition of suberin in their cell walls when they get mature.

AdmissionXpress
Career Enhancers . Future Planners . Counsellors

110. During the purification process for recombinant DNA technology, addition of chilled ethanol precipitates out :

(1) DNA

(2) Histones

(3) Polysaccharides

(4) RNA

Answer (1)

Sol. Various enzymes like protease, RNase, etc. are added to break down substances like proteins, RNA, etc. Once all these substances are broken down, DNA is left which is precipitated out by adding chilled ethanol.

Histones are basic proteins that help condense DNA in a cell.

111. Which of the following algae produce Carrageen?

(1) Brown algae

(2) Red algae

(3) Blue-green algae

(4) Green algae

Answer (2)

Sol.
- The cell wall of red algae is composed of agar, carrageen and funori along with cellulose.
- In brown algae cell wall contains algin while in green algae it is composed of cellulose and pectin.
- In blue green algae cell wall is composed of mucopeptides.

112. Plants follow different pathways in response to environment or phases of life to form different kinds of structures. This ability is called

(1) Flexibility

(2) Plasticity

(3) Maturity

(4) Elasticity

Answer (2)

Sol. Plants show plasticity which means the ability of plant to follow different pathways and produce different structures in response to environment.

113. The first stable product of CO_2 fixation in Sorghum is

(1) Oxaloacetic acid

(2) Succinic acid

(3) Phosphoglyceric acid

(4) Pyruvic acid

Answer (1)

Sol. Sorghum is a C_4 plant. The first stable product of CO_2 fixation in Sorghum is oxaloacetic acid.

The first stable product in C_3 cycle is 3-phosphoglyceric acid.

Pyruvic acid is the end product of glycolysis.

Succinic acid is an intermediate product in krebs cycle.

114. Which of the following algae contains mannitol as reserve food material?

(1) Gracilaria

(2) Volvox

(3) Ulothrix

(4) Ectocarpus

Answer (4)

Sol. Ectocarpus is a brown alga belongs to the class Phaeophyceae. Members of this class have mannitol and laminarin as stored food material.

Ulothrix and Volvox belong to Chlorophyceae (green algae). Members of this class have starch as reserve food material. Gracilaria is a member of red algae (Rhodophyceae). This class is characterised by having floridean starch as stored food material.

115. The plant hormone used to destroy weeds in a field

(1) NAA

(2) 2, 4-D

(3) IBA

(4) IAA

Answer (2)

Sol. Some synthetic auxins are used as weedicides. 2,4-D is widely used to remove broad leaved weeds or dicotyledonous weeds in cereal crops or monocotyledonous plants.

IAA and IBA are natural auxins.

NAA is a synthetic auxin.

AdmissionXpress
Career Enhancers . Future Planners . Counsellors

116. When the centromere is situated in the middle of two equal arms of chromosomes, the chromosome is referred as :

(1) Telocentric

(2) Sub-metacentric

(3) Acrocentric

(4) Metacentric

Answer (4)

Sol. When the centromere is situated in the middle of two equal arms of chromosomes, the chromosome is referred as Metacentric.

When the centromere is present slightly away from the middle, it is called sub-metacentric chromosome.

When the centromere is present very close to one end of the chromosome, it is called acrocentric chromosome.

When the centromere is present at terminal position, the chromosome is called telocentric.

117. Which of the following plants is monoecious?

(1) Chara

(2) Marchantia polymorpha

(3) Cycas circinalis

(4) Carica papaya

Answer (1)

Sol. When male and female sex organs are present on same plant body, such plants are said to be monoecious.

Most of the species of Chara are monoecious.

Cycas circinalis , Carica papaya and Marchantia polymorpha are dioecious.

118. The site of perception of light in plants during photoperiodism is

(1) Stem

(2) Axillary bud

(3) Leaf

(4) Shoot apex

Answer (3)

Sol. The site of perception of light in plants during photoperiodism is leaf.

The site of perception of low temperature stimulus during vernalisation is shoot apex and embryo.

Axillary bud are not sites of perception of photoperiod.

119. Diadelphous stamens are found in

(1) Citrus

(2) Pea

(3) China rose and citrus

(4) China rose

Answer (2)

Sol. Stamens are said to be diadelphous when these are united in two bundles e.g. Pea.

China rose has monoadelphous stamens while, Citrus has polyadelphous stamens. Monoadelphous stamens are grouped in single bundle whereas polyadelphous stamens occur in more than two bundles.

120. The production of gametes by the parents, formation of zygotes, the F_1 and F_2 plants, can be understood from a diagram called :

(1) Punch square

(2) Punnett square

(3) Net square

(4) Bullet square

Answer (2)

Sol. The production of gametes (n) by the parents (2n), the formation of the zygote (2n), the F_1 and F_2 plants can be understood from a diagram called Punnett square.

121. The term used for transfer of pollen grains from anthers of one plant to stigma of a different plant which, during pollination, brings genetically different types of pollen grains to stigma, is :

(1) Geitonogamy

(2) Chasmogamy

(3) Cleistogamy

(4) Xenogamy

Answer (4)

AdmissionXpress
Career Enhancers . Future Planners . Counsellors

Sol. Xenogamy refers to the transfer to pollen grains from anthers of one plant to stigma of a different plant which during pollination, brings genetically different types of pollen grains to stigma.

Cleistogamy is a condition is which flower does not open.

Geitonogamy refers to the transfer of pollen grain from anther to stigma of another flower of the same plant.

Chasmogamy is a condition in which flowers remain open.

122. Match List-I with List-II

List-I		List-II	
(a)	Protoplast fusion	(i)	Totipotency
(b)	Plant tissue culture	(ii)	Pomato
(c)	Meristem culture	(iii)	Somaclones
(d)	Micropropagation	(iv)	Virus free plants

Choose the correct answer from the options given below.

	(a)	(b)	(c)	(d)
(1)	(ii)	(i)	(iv)	(iii)
(2)	(iii)	(iv)	(i)	(ii)
(3)	(iv)	(iii)	(ii)	(i)
(4)	(iii)	(iv)	(ii)	(i)

Answer (1)

Sol.
- Pomato is obtained as a result of protoplast fusion.
- Totipotency is a property of explant to develop into whole plant body during plant tissue culture.
- Virus free plants can be obtained through meristem culture.
- Somaclones are obtained by the process of micropropagation.

123. The factor that leads to Founder effect in a population is :

(1) Genetic recombination

(2) Mutation

(3) Genetic drift

(4) Natural selection

Answer (3)

Sol. Change in gene frequency in a small population by chance is known as genetic drift. Genetic drift has two ramifications, one is bottle neck effect and another is founder's effect.

When accidentally a few individuals are dispersed and act as founders of a new isolated population, founder's effect is said to be observed.

Crossing over which occurs during gamete formation results in genetic recombination.

Mutations are random and directionless.

124. Genera like Selaginella and Salvinia produce two kinds of spores. Such plants are known as:

(1) Heterosorus

(2) Homosporous

(3) Heterosporous

(4) Homosorus

Answer (3)

Sol. Plants like Selaginella and Salvinia produce two kinds of spore i.e., microspores and macrospores. They are known as heterosporous.

Most of the pteridophytes produce single type of spores and are called homosporous

Sorus are brownish or yellowish cluster of spore-producing structures located on the lower surface of fern leaves.

125. A typical angiosperm embryo sac at maturity is:

(1) 7-nucleate and 8-celled

(2) 7-nucleate and 7-celled

(3) 8-nucleate and 8-celled

(4) 8-nucleate and 7-celled

Answer (4)

Sol. A typical angiospermic embryo sac has seven cells that are three antipodals, one central cell, one egg cell and two synergids.

The central cell has two polar nuclei, hence the embryo sac is eight nucleated.

126. Which of the following is not an application of PCR (Polymerase Chain Reaction)?

(1) Gene amplification

(2) Purification of isolated protein

(3) Detection of gene mutation

(4) Molecular diagnosis

Answer (2)

AdmissionXpress
Career Enhancers . Future Planners . Counsellors

Sol. PCR is Polymerase Chain Reaction.

It is used for making multiple copies of the gene.

Hence PCR is used for

- Gene amplification.
- PCR-based assays have been developed that detect the presence of gene sequences of the infectious agents.
- It is also used in detecting mutations.
- Protein is not the target of PCR. Hence, plays no role in its purification.

127. Inspite of interspecific competition in nature, which mechanism the competing species might have evolved for their survival?

(1) Competitive release

(2) Mutualism

(3) Predation

(4) Resource partitioning

Answer (4)

Sol.
- Inspite of interspecific competition the competing species may co-exist by doing resource partitioning.
- In mutualism two organisms are equally benefitted.
- In predation one organism (Predator) eats the another one (Prey).
- In competition release there occurs dramatical increase in population of a less distributed species when its superior competitor is removed.

128. Gemmae are present in

(1) Pteridophytes

(2) Some Gymnosperms

(3) Some Liverworts

(4) Mosses

Answer (3)

Sol. Gemmae are green, multicellular asexual buds that are produced by some liverworts like Marchantia.

Mosses reproduce vegetatively by fragmentation and budding of protonema.

Pteridophytes and Gymnosperms normally do not reproduce asexually

129. Match List-I with List-II .

	List - I		List - II
(a)	Cells with active cell division capacity	(i)	Vascular tissues
(b)	Tissue having all cells similar in structure and function	(ii)	Meristematic tissue
(c)	Tissue having different types of cells	(iii)	Sclereids
(d)	Dead cells with highly thickened walls and narrow lumen	(iv)	Simple tissue

Select the correct answer from the options given below.

	(a)	(b)	(c)	(d)
(1)	(iv)	(iii)	(ii)	(i)
(2)	(i)	(ii)	(iii)	(iv)
(3)	(iii)	(ii)	(iv)	(i)
(4)	(ii)	(iv)	(i)	(iii)

Answer (4)

Sol. (a) Meristematic tissues are those tissues which have cells with active cell division capacity.

(b) Simple tissues are those tissues which have all the cells similar in structure and function.

(c) Vascular tissues are complex permanent tissues hence they have different types of cells.

(d) Sclereids are sclerenchymatous cells which are dead with highly thickened walls and narrow lumen.

130. Mutations in plant cells can be induced by:

(1) Infrared rays

(2) Gamma rays

(3) Zeatin

(4) Kinetin

Answer (2)

Sol.
- Several kinds of radiation like gamma rays, X-rays, UV-rays cause mutation.
- These are physical mutagens.
- Such induced mutation in plants is done to develop improved varieties. The first natural cytokinin was isolated from unripe maize grain known as zeatin. The cytokinin that was obtained from degraded product of autoclaved herring sperm DNA was kinetin (N^6-furfuryl aminopurine). Infrared rays cause heating effect.

AdmissionXpress
Career Enhancers . Future Planners . Counsellors

131. Which of the following is a correct sequence of steps in a PCR (Polymerase Chain Reaction)?

(1) Denaturation, Extension, Annealing

(2) Extension, Denaturation, Annealing

(3) Annealing, Denaturation, Extension

(4) Denaturation, Annealing, Extension

Answer (4)

Sol. The first step in the polymerase chain reaction is denaturation during which strands of dsDNA separate. This requires temperature around 94°C.

This is followed by annealing in which primers anneal to 3' end of template DNA strand.

Annealing is followed by extension in which Taq polymerase adds nucleotides to 3'OH end of primers.

132. Complete the flow chart on central dogma.

(a) DNA $\xrightarrow{(b)}$ mRNA $\xrightarrow{(c)}$ (d)

(1) (a)-Translation; (b)-Replication;

(c)-Transcription;(d)-Transduction

(2) (a)-Replication; (b)-Transcription; (c)-Translation; (d)-Protein

(3) (a)-Transduction; (b)-Translation; (c)-Replication; (d)-Protein

(4) (a)-Replication; (b)-Transcription;

(c)-Transduction; (d)-Protein

Answer (2)

Sol.
- Formation of DNA from DNA is replication.
- Formation of mRNA from DNA is called Transcription.
- Formation of protein from mRNA is called Translation.
- So, (a) is Replication

  (b) is Transcription

  (c) is Translation

  (d) is Protein
- Transduction is transfer of genetic material from one bacterium to another with the help of virus or a bacteriophage.

133. Match List-I with List-II.

	List-I		List-II
(a)	Cristae	(i)	Primary constriction in chromosome
(b)	Thylakoids	(ii)	Disc-shaped sacs in Golgi apparatus
(c)	Centromere	(iii)	Infoldings in mitochondria
(d)	Cisternae	(iv)	Flattened membranous sacs in stroma of plastids

Choose the correct answer from the options given below.

	(a)	(b)	(c)	(d)
(1)	(i)	(iv)	(iii)	(ii)
(2)	(iii)	(iv)	(i)	(ii)
(3)	(ii)	(iii)	(iv)	(i)
(4)	(iv)	(iii)	(ii)	(i)

Answer (2)

Sol. The inner membrane of mitochondria forms infoldings called cristae.

Thylakoids are flattened membranous sacs in stroma of plastids.

Cisternae are disc shaped sacs in Golgi apparatus.

Primary constriction in chromosome that holds two chromatids together is called centromere.

Hence correct option is (2)- a(iii), b(iv), c(i), d(ii)

134. DNA strands on a gel stained with ethidium bromide when viewed under UV radiation, appear as

(1) Bright orange bands

(2) Dark red bands

(3) Bright blue bands

(4) Yellow bands

Answer (1)

Sol. After the bands are stained, they are viewed in UV light. The bands appear bright orange in colour. Ethidium bromide is the intercalating agent that stacks in between the nitrogenous bases.

Admission Xpress
Career Enhancers . Future Planners . Counsellors

Admission Xpress
Career Enhancers . Future Planners . Counsellors

135. Which of the following statements is not correct?

(1) Pyramid of biomass in sea is generally upright.

(2) Pyramid of energy is always upright.

(3) Pyramid of numbers in a grassland ecosystem is upright.

(4) Pyramid of biomass in sea is generally inverted.

Answer (1)

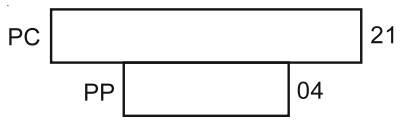

Sol. Pyramid of biomass in sea is inverted. For example, biomass of zooplanktons is higher than that of phytoplanktons as life span of former is longer and the latter multiply much faster though having shorter life span.

Small standing crop of phytoplanktons supports large standing crop of zooplankton

SECTION - B

136. Which of the following statements is incorrect ?

(1) In ETC (Electron Transport Chain), one molecule of NADH + H^+ gives rise to 2 ATP molecules, and one $FADH_2$ gives rise to 3 ATP molecules

(2) ATP is synthesized through complex V

(3) Oxidation-reducation reactions produce proton gradient in respiration

(4) During aerobic respiration, role of oxygen is limited to the terminal stage

Answer (1)

Sol. During respiration, process of ATP synthesis is explained by chemiosmotic model. It says that a proton gradient is required for ATP synthesis that is established by oxidation-reduction reactions.

In ETC, one NADH + H^+ produces 3 ATP while one $FADH_2$ produces 2 ATP molecules.

ATP is synthesised via complex V.

In ETS, oxygen acts as terminal electron acceptor.

137. In the exponential growth equation $N_t = N_0e^{rt}$, e represents

(1) The base of exponential logarithms

(2) The base of natural logarithms

(3) The base of geometric logarithms

(4) The base of number logarithms

Answer (2)

Sol. In the exponential growth equation $N_t = N_0e^{rt}$,

e represents the base of natural logarithms

N_t = Population density after time t

N_0 = Population density at time zero

r = Intrinsic rate of natural increase called biotic potential.

138. DNA fingerprinting involves identifying differences in some specific regions in DNA sequence, called as

(1) Repetitive DNA (2) Single nucleotides

(3) Polymorphic DNA (4) Satellite DNA

Answer (1)

Sol.
- DNA fingerprinting involves identifying differences in some specific regions in DNA sequence called as repetitive DNA.
- The basis of DNA fingerprinting is VNTR (a satellite DNA as probe that show very high degree of polymorphism)
- Polymorphism is the variation at genetic level. Allelic sequence variation has traditionally been described as a DNA polymorphism.

139. What is the role of RNA polymerase III in the process of transcription in eukaryotes?

(1) Transcribes tRNA, 5s rRNA and snRNA

(2) Transcribes precursor of mRNA

(3) Transcribes only snRNAs

(4) Transcribes rRNAs (28S, 18S and 5.8S)

Answer (1)

Sol.
- RNA polymerase III transcribes tRNA, ScRNA, 5S rRNA and SnRNA.
- RNA polymerase I transcribes 5.8S, 18S and 28S rRNA.
- RNA polymerase II transcribes hnRNA which is precursor of mRNA

AdmissionXpress
Career Enhancers . Future Planners . Counsellors

140. Which of the following statements is incorrect ?

(1) Stroma lamellae have PS I only and lack NADP reductase

(2) Grana lamellae have both PS I and PS II

(3) Cyclic photophosphorylation involves both PS I and PS II

(4) Both ATP and NADPH + H $^{+}$ are synthesized during non-cyclic photophosphorylation

Answer (3)

Sol. • Cyclic photophosphorylation involves only PS I. Both PS I and PS II are involved in non-cyclic photophosphorylation where both ATP and NADPH + H $^{+}$ are synthesized.

• Both PS I and PS II are found on grana lamellae whereas stroma lamellae have PS I only and lack NADP reductase.

141. Plasmid pBR322 has Pstl restriction enzyme site within gene amp^{R} that confers ampicillin resistance. If this enzyme is used for inserting a gene for -galactoside production and the recombinant plasmid is inserted in an E.coli strain

(1) The transformed cells will have the ability to resist ampicillin as well as produce -galactoside

(2) It will lead to lysis of host cell

(3) It will be able to produce a novel protein with dual ability

(4) It will not be able to confer ampicillin resistance to the host cell

Answer (4)

Sol. pBR322 is a commonly used cloning vector. When the gene for -galactoside is inserted in the ampicillin resistance gene by using Pst I, the recombinant E.coli will lose ampicillin resistance due to insertional inactivation of the antibiotic resistance gene.

The host (recombinant) cell will produce -galactoside which is not a novel protein nor does it have dual ability.

The transformed cells cannot resist ampicillin as they have lost ampicillin resistance.

A recombinant E. coli is produced and the host cell will not undergo lysis due to insertion of -galactoside gene.

142. Match Column-I with Column-II

	Column-I		Column-II
(a)	% ⚥ $K_{(5)}C_{1+2+(2)}A_{(9)+1}\underline{G}_{1}$	(i)	Brassicaceae
(b)	⊕ ⚥ $K_{(5)}\overset{\frown}{C_{(5)}A_{5}}\underline{G}_{(2)}$	(ii)	Liliaceae
(c)	⊕ ⚥ $\overset{\frown}{P_{(3+3)}A_{3+3}}\underline{G}_{(3)}$	(iii)	Fabaceae
(d)	⊕ ⚥ $K_{2+2}C_{4}A_{2-4}\underline{G}_{(2)}$	(iv)	Solanaceae

Select the correct answer from the options given below.

	(a)	(b)	(c)	(d)
(1)	(i)	(ii)	(iii)	(iv)
(2)	(ii)	(iii)	(iv)	(i)
(3)	(iv)	(ii)	(i)	(iii)
(4)	(iii)	(iv)	(ii)	(i)

Answer (4)

Sol. The floral formula of

Brassicaceae family – ⊕ ⚥ $K_{2+2}C_{4}A_{2+4}G_{(2)}$

Solanacae family – ⊕ ⚥ $K_{(5)}\overset{\frown}{C_{(5)}A_{5}}\underline{G}_{(2)}$

Fabaceae family – % ⚥ $K_{(5)}C_{1+2+(2)}A_{(9)+1}\underline{G}_{1}$

Liliaceae family – ⊕ ⚥ $\overset{\frown}{P_{(3+3)}A_{3+3}}\underline{G}_{(3)}$

So a(iii), b(iv), c(ii), d(i) is correct matching.

143. Select the correct pair.

(1) In dicot leaves, vascular bundles are surrounded by large thick-walled cells - Conjunctive tissue

(2) Cells of medullary rays that form part of cambial ring - Interfascicular cambium

(3) Loose parenchyma cells rupturing the epiderm is and forming a lens shaped opening in bark - S pongy parenchyma

(4) Large colorless empty cells in the epidermis of grass leaves - Subsidiary cells

Answer (2)

AdmissionXpress
Career Enhancers . Future Planners . Counsellors

Sol.
- When the cells of medullary rays differentiated, they give rise to the new cambium called interfascicular cambium.
- Loose parenchyma cells rupturing the epidermis and forming a lens-shaped opening in bark are called complementary cells.
- Large colourless empty cells in the epidermis of grass leaves are called bulliform cells.
- In dicot leave, vascular bundles are surrounded by large thick walled cells called bundle sheath cells.

144. Identify the correct statement.

(1) RNA polymerase binds with Rho factor to terminate the process of transcription in bacteria

(2) The coding strand in a transcription unit is copied to an mRNA

(3) Split gene arrangement is characteristic of prokaryotes

(4) In capping, methyl guanosine triphosphate is added to the 3' end of hnRNA

Answer (1)

Sol.
- Split gene arrangement is characterstic of eukaryotes.
- In capping 5-methyl guanosine triphosphate is added at 5 end of hnRNA.
- At 3 end poly-A tail is added.
- The non coding or template strand is copied to an mRNA. RNA polymerase accociate with factor (Rho factor) and it alters the specificity of the RNA polymerase to terminate the processes.

145. Match List-I with List-II.

	List-I		List-II
(a)	S phase	(i)	Proteins are synthesized
(b)	G_2 phase	(ii)	Inactive phase
(c)	Quiescent stage	(iii)	Interval between mitosis and initiation of DNA replication
(d)	G_1 phase	(iv)	DNA replication

Choose the correct answer from the options given below.

	(a)	(b)	(c)	(d)
(1)	(iv)	(ii)	(iii)	(i)
(2)	(iv)	(i)	(ii)	(iii)
(3)	(ii)	(iv)	(iii)	(i)
(4)	(iii)	(ii)	(i)	(iv)

Answer (2)

Sol.
- In S phase DNA replication takes place.
- In G_2 phase there is synthesis of proteins, RNA etc.
- Quiescent stage is inactive stage of cell cycle but cells remain metabolically active in this stage.
- G_1 phase is the interval between mitosis and initiation of DNA replication.

146. Match List-I with List-II .

	List-I		List-II
(a)	Protein	(i)	C = C double bonds
(b)	Unsaturated fatty acid	(ii)	Phosphodiester bonds
(c)	Nucleic acid	(iii)	Glycosidic bonds
(d)	Polsyaccharide	(iv)	Peptide bonds

Choose the correct answer from the options given below.

	(a)	(b)	(c)	(d)
(1)	(i)	(iv)	(iii)	(ii)
(2)	(ii)	(i)	(iv)	(iii)
(3)	(iv)	(iii)	(i)	(ii)
(4)	(iv)	(i)	(ii)	(iii)

Answer (4)

Sol.
- In a polypeptide or a protein, amino acids are linked by a peptide bond which is formed when the carboxyl (–COOH) group of one amino acid reacts with amino ($-NH_2$) group of the next amino acid with the elimination of a water moiety.
- Unsaturated fatty acids are with one or more C = C double bonds.
- In nucleic acids, a phosphate moiety links the 3 -carbon of one sugar of one nucleotide to the 5 -carbon of the sugar of the succeeding nucleotide. The bond between the phosphate and hydroxyl group is an ester bond. As there is one such ester bond on either side, it is called phosphodiester bond.
- In a polysaccharide, the individual monosaccharides are linked by a glycosidic bond.

AdmissionXpress Career Enhancers . Future Planners . Counsellors

AdmissionXpress Career Enhancers . Future Planners . Counsellors

147. Match Column-I with Column-II .

	Column-I		Column-II
(a)	*Nitrococcus*	(i)	Denitrification
(b)	*Rhizobium*	(ii)	Conversion of ammonia to nitrite
(c)	*Thiobacillus*	(iii)	Conversion of nitrite to nitrate
(d)	*Nitrobacter*	(iv)	Conversion of atmospheric nitrogen to ammonia

Choose the correct answer from options given below.

	(a)	(b)	(c)	(d)
(1)	(i)	(ii)	(iii)	(iv)
(2)	(iii)	(i)	(iv)	(ii)
(3)	(iv)	(iii)	(ii)	(i)
(4)	(ii)	(iv)	(i)	(iii)

Answer (4)

Sol.
- Nitrogen fixation is conversion of atmospheric N_2 to NH_3 (ammonia). It is carried out by N_2 fixers such as Rhizobium .
- NH_3 is converted to NO_2^-(nitrite) by nitrifying bacteria such as Nitrococcus .
- Then NO_2^- is converted to NO_3 (nitrate) by nitrfying bacteria called Nitrobacter .
- Thiobacillus carries out denitrification, a process where NO_2 / NO_3 is converted to N_2.

148. W hich of the following statements is correct ?

(1) Fusion of protoplasms between two motile on non-motile gametes is called plasmogamy

(2) Organisms that depend on living plants are called saprophytes

(3) Some of the organisms can fix atmospheric nitrogen in specialized cells called sheath cells

(4) Fusion of two cells is called Karyogamy

Answer (1)

Sol.
- In some blue-green algae specialised cells called heterocyst fixes atmospheric nitrogen into ammonia.
- Fusion of two nuclei is called Karyogamy.
- Organisms that depend on living plants are parasites, saprophytes grow on dead material.
- Fusion of protoplasts of two cells is called plasmogamy.

149. Now a days it is possible to detect the mutated gene causing cancer by allowing radioactive probe to hybridise its complimentary DNA in a clone of cells, followed by its detection using autoradiography because :

(1) mutated gene completely and clearly appears on a photographic film

(2) mutated gene does not appear on a photographic film as the probe has no complementarity with it

(3) mutated gene does not appear on photographic film as the probe has complementarity with it

(4) mutated gene partially appears on a photographic film

Answer (2)

Sol. Autoradiography allows the detection/localisation of radioactive isotope within a biological sample.

Probe is a radiolabelled ss DNA or ss RNA depending on the technique. To identify the mutated gene probe is allowed to hybridise to its complementary DNA in a clone of cells followed by detection using autoradiography. The mutated gene will not appear on the photographic film, because the probe does not have complementarity with the mutated gene.

150. In some members of which of the following pairs of families, pollen grains retain their viability for months after release?

(1) Poaceae ; Leguminosae

(2) Poaceae ; Solanaceae

(3) Rosaceae ; Leguminosae

(4) Poaceae ; Rosaceae

Answer (3)

Sol.
- In members of some plant families like Solanaceae, Rosaceae and Leguminosae the pollen grains retain their viability for several months.
- In cereals (Poaceae) pollen grains retain viability for around 30 minutes.

AdmissionXpress
Career Enhancers . Future Planners . Counsellors

ZOOLOGY

SECTION - A

151. Which of the following is not an objective of Biofortification in crops?

(1) Improve resistance to diseases

(2) Improve vitamin content

(3) Improve micronutrient and mineral content

(4) Improve protein content

Answer (1)

Sol. Biofortification improves vitamin content, protein content and micronutrient and mineral content.

It does not create resistance in plants against diseases.

152. If Adenine makes 30% of the DNA molecule, what will be the percentage of Thymine, Guanine and Cytosine in it?

(1) T : 20 ; G : 20 ; C : 30

(2) T : 30 ; G : 20 ; C : 20

(3) T : 20 ; G : 25 ; C : 25

(4) T : 20 ; G : 30 ; C : 20

Answer (2)

Sol. According to Chargaff's rule, for a double stranded DNA,

A T ,

A 30%, ⇒ T 30%

Since C G

100 A T

100 30 30

100 60 40%

and C= G = 20% each

A 30%

T 30%

G 20%

C 20%

153. The fruit fly has 8 chromosomes (2n) in each cell. During interphase of Mitosis if the number of chromosomes at G_1 phase is 8, what would be the number of chromosomes after S phase?

(1) 16 (2) 4

(3) 32 (4) 8

Answer (4)

Sol. In S phase there is duplication of DNA. So amount of DNA increases but not the chromosome number.

So, if the number of chromosomes at G_1 phase is 8 in fruit fly then the number of chromosomes will be same in S phase that is 8 only.

154. Which one of the following is an example of Hormone releasing IUD?

(1) LNG 20 (2) Cu 7

(3) Multiload 375 (4) CuT

Answer (1)

Sol. LNG-20 is a hormone releasing IUD which makes the uterus unsuitable for implantation and the cervix hostile to sperms.

Multiload 375, CuT and Cu7 are copper releasing IUDs which suppress sperm motility and the fertilizing capacity of sperms.

155. Succus entericus is referred to as:

(1) Intestinal juice (2) Gastric juice

(3) Chyme (4) Pancreatic juice

Answer (1)

Sol. Option (1) is correct because succus entericus is referred to as intestinal juice.

Chyme is name given to acidic food present in stomach.

Exocrine secretion of pancreatic acini is called pancreatic juice.

Secretion of gastric glands present in stomach is called gastric juice.

156. A specific recognition sequence identified by endonucleases to make cuts at specific positions within the DNA is:

(1) Okazaki sequences

(2) Palindromic Nucleotide sequences

(3) Poly(A) tail sequences

(4) Degenerate primer sequence

Answer (2)

AdmissionXpress
Career Enhancers . Future Planners . Counsellors

Sol. Each restriction endonuclease recognizes a specific palondromic nucleotide sequence in the DNA. Once it finds its specific recognition sequence it bind to DNA and cuts each of the two strands of DNA.

During post transcriptional modification in eukaryotes, poly(A) tail (200–300 adenylate residues) are added at 3' end of hnRNA.

During DNA replication Okazaki fragments are synthesized discontinuously and joined by DNA ligase.

A PCR primer sequence is termed degenerate if some of its position have several possible bases.

157. Read the following statements

(a) Metagenesis is observed in Helminths.

(b) Echinoderms are triploblastic and coelomate animals.

(c) Round worms have organ-system level of body organization.

(d) Comb plates present in ctenophores help in digestion.

(e) Water vascular system is characteristic of Echinoderms.

Choose the correct answer from the options given below.

(1) (a), (b) and (c) are correct

(2) (a), (d) and (e) are correct

(3) (b), (c) and (e) are correct

(4) (c), (d) and (e) are correct

Answer (3)

Sol. Metagenesis (alternation of generation) is observed in members of phylum Coelenterata (Cnidaria).

Echinoderms are triploblastic and coelomate animals as true coelom is observed in them.

Roundworms (Aschelminths) have organ system level of organization.

Comb plates present in ctenophores help in locomotion.

Water vascular system is seen in echinoderms, which helps in locomotion, capture and transport of food and respiration.

158. With regard to insulin choose correct options.

(a) C-peptide is not present in mature insulin.

(b) The insulin produced by rDNA technology has C-peptide.

(c) The pro-insulin has C-peptide

(d) A-peptide and B-peptide of insulin are interconnected by disulphide bridges.

Choose the correct answer from the options given below

(1) (b) and (c) only

(2) (a), (c) and (d) only

(3) (a) and (d) only

(4) (b) and (d) only

Answer (2)

Sol. Insulin is synthesized as a pro-hormone which contains A-chain, B-chain and an extra stretch called the C-peptide.

C-peptide is not present in mature insulin called humulin.

Chains A and B are connected by interchain disulphide bridges.

159. Match List - I with List - II

	List -I		List -II
(a)	Metamerism	(I)	Coelenterata
(b)	Canal system	(ii)	Ctenophora
(c)	Comb plates	(iii)	Annelida
(d)	Cnidoblasts	(iv)	Porifera

Choose the correct answer from the options given below.

	(a)	(b)	(c)	(d)
(1)	(iii)	(iv)	(i)	(ii)
(2)	(iii)	(iv)	(ii)	(i)
(3)	(iv)	(i)	(ii)	(iii)
(4)	(iv)	(iii)	(i)	(ii)

Answer (2)

Admission Xpress
Career Enhancers . Future Planners . Counsellors

Admission Xpress
Career Enhancers . Future Planners . Counsellors

Sol. Metamerism is commonly seen in the members of phylum Annelida where the body is externally and internally divided into segments with a serial repetition of atleast some organs.

Water canal system is present in the members of phylum Porifera.

The body of ctenophores bears 8 external rows of ciliated comb plates which help in locomotion.

Cnidoblasts or cnidocytes are characteristic feature of cnidarians (coelentrata).

160. Dobson units are used to measure thickness of:

(1) Stratosphere (2) Ozone

(3) Troposphere (4) CFCs

Answer (2)

Sol. The thickness of the ozone in a column of air from the ground to the top of atmosphere is measured in term of Dobson unit (1 DU = 1ppb).

The lowermost layer of atmosphere is called troposphere.

CFCs are ozone depleting substances. Ozone found in upper part of atmosphere (the stratosphere) is called good ozone.

161. Which one of the following organisms bears hollow and pneumatic long bones?

(1) Hemidactylus

(2) Macropus

(3) Ornithorhynchus

(4) Neophron

Answer (4)

Sol. Hollow and pneumatic long bones are present in animals that belong to class Aves e.g., Neophron (vulture).

Ornithorhynchus (Platypus) and Macropus (Kangaroo) belong to class Mammalia.

Hemidactylus (Wall lizard) is a member of class Reptilia.

162. Which of the following RNAs is not required for the synthesis of protein?

(1) tRNA (2) rRNA

(3) siRNA (4) mRNA

Answer (3)

Sol. siRNA are small interfering RNA also called silencing RNA. It is a class of double-stranded RNA, non-coding RNA molecules.

mRNA is messenger RNA that carries genetic information provided by DNA.

tRNA carries amino acids to the mRNA during translation.

rRNA is structural RNA that forms ribosomes which are involved in translation.

163. S phincter of oddi is present at:

(1) Junction of hepato-pancreatic duct and duodenum

(2) Gastro-oesophageal junction

(3) Junction of jejunum and duodenum

(4) Ileo-caecal junction

Answer (1)

Sol. The bile duct and the pancreatic duct open together into the duodenum as the common hepato-pancreatic duct which is guarded by a sphincter called the sphincter of Oddi.

Ileo-caecal valve is present at the junction of ileum and caecum to prevent the backflow of faecal matter into the ileum in humans.

Gastro-oesphageal sphincter regulates the opening of oesophagus into stomach.

164. Which stage of meiotic prophase shows terminalisation of chiasmata as its distinctive feature?

(1) Zygotene

(2) Diakinesis

(3) Pachytene

(4) Leptotene

Answer (2)

Sol. In meiosis I, chiasmata (X shaped structure) is formed in diplotene stage while it terminalise in diakinesis stage.

Bivalents are formed in zygotene stage and crossing over takes place in pachytene stage.

Compaction of chromosomal material occurs in leptotene stage.

Admission Xpress Career Enhancers . Future Planners . Counsellors

Admission Xpress
Career Enhancers . Future Planners . Counsellors

165. For effective treatment of the disease, early diagnosis and understanding its pathophysiology is very important. Which of the following molecular diagnostic techniques is very useful for early detection?

(1) Southern Blotting Technique

(2) ELISA Technique

(3) Hybridization Technique

(4) Western Blotting Technique

Answer (1/2*)

Sol. ELISA can be used for early detection of an infection either by detecting the presence of pathogenic antigen or by detecting the antibodies synthesized against the pathogen.

Option (1) Southern blotting is used to detect a specific DNA sequence in the given sample and can be detected prior to antibody formation. One can detect presence of pathogenic DNA/RNA.

In hybridization technique a ssDNA/ssRNA tagged with a radioactive molecule (probe) is allowed to hybridize its complementary DNA in a clone of cells followed by detection using autoradiography. It is used to find a mutated gene.

Western blotting technique is used to detect a specific protein molecule among a mixture of proteins.

166. Which of the following characteristics is incorrect with respect to cockroach?

(1) Hypopharynx lies within the cavity enclosed by the mouth parts

(2) In females, 7 th-9th sterna together form a genital pouch

(3) 10 th abdominal segment in both sexes, bears a pair of anal cerci

(4) A ring of gastric caeca is present at the junction of midgut and hind gut

Answer (4)

Sol. Option (4) is incorrect because a ring of gastric caecae is present at the junction of foregut and midgut. At the junction of midgut and hindgut, malpighian tubules are present.

Hypopharynx lies within the cavity enclosed by mouthparts.

In female cockroach, the 7 th sternum is boat shaped and together with the 8 th and 9 th sterna forms a genital pouch.

10th abdominal segment in both sexes, bears a pair of anal cerci and 9 th sternum only in male cockroach, bears a pair of chitinous anal style.

167. The partial pressures (in mm Hg) of oxygen (O_2) and carbon dioxide (CO_2) at alveoli (the site of diffusion) are:

(1) $pO_2 = 40$ and $pCO_2 = 45$

(2) $pO_2 = 95$ and $pCO_2 = 40$

(3) $pO_2 = 159$ and $pCO_2 = 0.3$

(4) $pO_2 = 104$ and $pCO_2 = 40$

Answer (4)

Sol. Option (4) is correct because pO_2 in alveoli is 104 mm Hg and pCO_2 in alveoli is 40 mmHg.

In atmosphere, pO_2 is 159 mm Hg and pCO_2 is 0.3 mm Hg.

In deoxygenated blood, pO_2 is 40 mmHg and pCO_2 is 45 mmHg.

In oxygenated blood, pO_2 is 95 mmHg and pCO_2 is 40 mmHg.

168. Identify the incorrect pair

(1)	Toxin	–	Abrin
(2)	Lectins	–	Concanavalin A
(3)	Drugs	–	Ricin
(4)	Alkaloids	–	Codeine

Answer (3)

Sol. Option (3) is incorrect because ricin is a toxin obtained from Ricinus plant. Vinblastin and curcumin are drugs.

Morphine and codeine are alkaloids.

Abrin is also a toxin obtained by plant Abrus.

Concanavalin A is a lectin.

169. W hich is the "Only enzyme" that has "Capability" to catalyse Initiation, Elongation and Termination in the process of transcription in prokaryotes?

(1) DNA dependent RNA polymerase

(2) DNA Ligase

(3) DNase

(4) DNA dependent DNA polymerase

Answer (1)

AdmissionXpress
Career Enhancers . Future Planners . Counsellors

Sol. In prokaryotes, the DNA dependent RNA polymerase is a holoenzyme that is made of polypeptides ($_2$ ') . It is responsible for initiation, elongation and termination during transcription.

DNase degrades DNA.

DNA dependent DNA polymerase is involved in replication of DNA.

DNA ligase joins the discontinuously sysnthesised fragments of DNA.

170. Select the favourable conditions required for the formation of oxyhaemoglobin at the alveoli.

(1) Low pO_2, high pCO_2, more H^+, higher temperature

(2) High pO_2, high pCO_2, less H^+, higher temperature

(3) Low pO_2, low pCO_2, more H^+, higher temperature

(4) High pO_2, low pCO_2, less H^+, lower temperature

Answer (4)

Sol. The factors favourable for the formation of oxyhaemoglobin at the alveolar level are; high pO_2, low pCO_2, less H^+ concentration and lower temperature.

The conditions favourable for the dissociation of oxygen from oxyhaemoglobin at the tissue level are; low pO_2, high pCO_2, high H^+ concentration and high temperature.

171. Persons with 'AB' blood group are called as "Universal recipients". This is due to :

(1) Absence of antigens A and B in plasma

(2) Presence of antibodies, anti-A and anti-B, on RBCs

(3) Absence of antibodies, anti-A and anti-B, in plasma

(4) Absence of antigens A and B on the surface of RBCs

Answer (3)

Sol. Option (3) is correct because persons with 'AB' blood group contain antigens 'A' and 'B' but lack antibodies anti-A and anti-B in plasma. So, persons with 'AB' blood group can accept blood from persons with AB as well as the other groups of blood due to lack of antibodies in their blood. Therefore, such persons are called "Universal recipients".

172. Match the following:

	List-I		List-II
(a)	*Physalia*	(i)	Pearl oyster
(b)	*Limulus*	(ii)	Portuguese Man of War
(c)	*Ancylostoma*	(iii)	Living fossil
(d)	*Pinctada*	(iv)	Hookworm

Choose the correct answer from the option given below.

	(a)	(b)	(c)	(d)
(1)	(iv)	(i)	(iii)	(ii)
(2)	(ii)	(iii)	(iv)	(i)
(3)	(i)	(iv)	(iii)	(ii)
(4)	(ii)	(iii)	(i)	(iv)

Answer (2)

Sol. Option (2) is correct because Physalia is commonly known as Portuguese man of war.

Limulus is considered as a living fossil and commonly known as king crab.

Ancylostoma is a roundworm and commonly known as hookworm.

Pinctada is commonly known known as pearl oyster, included in phylum Mollusca.

173. In a cross between a male and female, both heterozygous for sickle cell anaemia gene, what percentage of the progeny will be diseased?

(1) 75%

(2) 25%

(3) 100%

(4) 50%

Answer (2)

Sol. According to given question;

$Hb^AHb^S \times Hb^AHb^S$ (Parents)

$\downarrow$

Hb^SHb^S, Hb^AHb^S, Hb^AHb^S, Hb^AHb^A (Progenies)

Total number of affected progenies = 1

Percentage of diseased/affected progenies

$$\frac{1}{4} \quad 100 = 25\%$$

AdmissionXpress
Career Enhancers . Future Planners . Counsellors

174. V eneral diseases can spread through :

(a) Using sterile needles

(b) Transfusion of blood from infected person

(c) Infected mother to foetus

(d) Kissing

(e) Inheritance

Choose the correct answer from the options given below

(1) (b), (c) and (d) only (2) (b) and (c) only

(3) (a) and (c) only (4) (a), (b) and (c) only

Answer (2)

Sol. Venereal diseases or sexually transmitted diseases or infections are transmitted by sharing of infected needles, surgical instruments with infected person, transfusion of blood or from an infected mother to foetus.

Venereal diseases are not transmitted through kissing or inheritance.

175. Chronic auto immune disorder affecting neuro muscular junction leading to fatigue, weakening and paralysis of skeletal muscle is called as:

(1) Muscular dys trophy (2) Myasthenia gravis

(3) Gout (4) Arthritis

Answer (2)

Sol. Option (2) is correct because myasthenia gravis is a chronic auto immune disorder affecting neuromuscular junction leading to fatigue, weakening and paralysis of skeletal muscle.

Gout is caused due to deposition of uric acid crystals in joints leading to its inflammation.

Inflammation of joints is commonly known as arthritis.

Muscular dystrophy is a genetic disorder which results in progressive degeneration of skeletal muscle.

176. Which one of the following belongs to the family Muscidae?

(1) Grasshopper (2) Cockroach

(3) House fly (4) Fire fly

Answer (3)

Sol. Option (3) is correct because housefly belongs to the family Muscidae, class Insecta and phylum Arthropoda.

Fire flies are placed in family Lampyridae of class insecta.

Grasshopper is also an insect placed in family Acrididae.

Cockroach is also an insect placed in family Blattidae.

177. Match List-I with List-II.

	List-I		List-II
(a)	Vaults	(i)	Entry of sperm through Cervix is blocked
(b)	IUDs	(ii)	Removal of Vas deferens
(c)	Vasectomy	(iii)	Phagocytosis of sperms within the Uterus
(d)	Tubectomy	(iv)	Removal of fallopian tube

Choose the correct answer from the option given below

	(a)	(b)	(c)	(d)
(1)	(i)	(iii)	(ii)	(iv)
(2)	(ii)	(iv)	(iii)	(i)
(3)	(iii)	(i)	(iv)	(ii)
(4)	(iv)	(ii)	(i)	(iii)

Answer (1)

Sol. Diaphragms, cervical caps and vaults are barrier methods of contraception for female which works by blocking the entry of sperms through the cervix.

IUDs increase phagocytosis of sperms within the uterus.

Vasectomy is a surgical method of contraception in males in which a small part of the vas deferens is removed or tied up through a small incision on the scrotum.

Tubectomy is a surgical method of contraception in females where a small part of the fallopian tube is removed or tied up through a small incision in the abdomen or through vagina.

AdmissionXpress
Career Enhancers . Future Planners . Counsellors

178. During the process of gene amplification using PCR, if very high temperature is not maintained in the beginning, then which of the following steps of PCR will be affected first?

(1) Extension

(2) Denaturation

(3) Ligation

(4) Annealing

Answer (2)

Sol. Option (2) is correct. High temperature about 94°C is required for the process of denaturation whic is the first step of PCR.

Ligation of DNA fragments is performed with the help of an enzyme called DNA ligase.

Annealing is performed at 50°-60°C which is the second step that can get affected.

Addition of nucleotides to the primer, synthesizing a new DNA strand using only the template sequences with the help of enzyme DNA polymerase is called primer extension/ polymerisation.

179. Which enzyme is responsible for the conversion of inactive fibrinogens to fibrins?

(1) Renin

(2) Epinephrine

(3) Thrombokinase

(4) Thrombin

Answer (4)

Sol. During coagulation of blood, an enzyme complex thrombokinase helps in the conversion of prothrombin (present in plasma) into thrombin.

Thrombin further helps in the conversion of inactive fibrinogens into fibrins which form network of threads.

Renin is secreted by JG cells in response to fall in glomerular blood flow, which converts angiotensinogen in blood to angiotensin-I

Epinephrine or adrenaline is secreted by adrenal medulla in response to stress of any kind and during emergency.

180. The organelles that are included in the endomembrane system are

(1) Endoplasmic reticulum, Golgi complex, Lysosomes and Vacuoles

(2) Golgi complex, Mitochondria, Ribosomes and Lysosomes

(3) Golgi complex, Endoplasmic reticulum, Mitochondria and Lysosomes

(4) Endoplasmic reticulum, Mitochondria, Ribosomes and Lysosomes

Answer (1)

Sol. Endomembrane system consist of endoplasmic reticulum, Golgi complex, vacuoles and lysosomes.

Mitochondria is semi-autonomous cell organelle.

Ribosome is non-membranous cell organelle.

181. Match List-I with List-II

	List-I		List-II
(a)	*Aspergillus niger*	(i)	Acetic Acid
(b)	*Acetobacter aceti*	(ii)	Lactic Acid
(c)	*Clostridium butylicum*	(iii)	Citric Acid
(d)	*Lactobacillus*	(iv)	Butyric Acid

Choose the correct answer from the options given below

	(a)	(b)	(c)	(d)
(1)	(i)	(ii)	(iii)	(iv)
(2)	(ii)	(iii)	(i)	(iv)
(3)	(iv)	(ii)	(i)	(iii)
(4)	(iii)	(i)	(iv)	(ii)

Answer (4)

Sol. Aspergilus niger is involved in production of citric acid. Acetobacter aceti is involved in production of acetic acid. Clostridium butylicum is involved in production of butyric acid whereas Lactobacillus is involved in the production of lactic acid.

So a(iii), b(i), c(iv), d(ii) is correct matching.

182. Receptors for sperm binding in mammals are present on :

(1) Vitelline membrane (2) Perivitelline space

(3) Zona pellucida (4) Corona radiata

Answer (3)

AdmissionXpress
Career Enhancers . Future Planners . Counsellors

Sol. Option (3) is correct because zona pellucida has receptors for sperm binding (ZP3 receptors) in mammals.

Corona radiata is a layer of radially arranged cells of membrana granulosa.

Perivitelline space is present in between vitelline membrane and zona pellucida.

183. Which of the following statements wrongly represents the nature of smooth muscle?

(1) They are involuntary muscles

(2) Communication among the cells is performed by intercalated discs

(3) These muscles are present in the wall of blood vessels

(4) These muscle have no striations

Answer (2)

Sol. Option (2) is incorrect because intercalated discs are found only in cardiac muscle tissue.

Smooth muscle fibres are non-striated and involuntary in nature and are present in the wall of blood vessels, uterus, gall bladder, alimentary canal etc.

184. The centriole undergoes duplication during:

(1) Prophase (2) Metaphase

(3) G_2 phase (4) S-p hase

Answer (4)

Sol. During S phase of cell cycle replication of DNA takes place. In animal cells during S phase, centriole duplicates in the cytoplasm.

In G_2 phase there is duplication of mitochondria, chloroplast and Golgi bodies. Tubulin portein is also synthesized during this phase.

During prophase, condensation of chromatin starts.

During metaphase, chromosomes get aligned at equator to form metaphasic plate.

185. Erythropoietin hormone which stimulates R.B.C. formation is produced by:

(1) The cells of rostral adenohypophysis

(2) The cells of bone marrow

(3) Juxtaglomerular cells of the kidney

(4) Alpha cells of pancreas

Answer (3)

Sol. Option (3) is correct because Juxtaglomerular cells of kidney secrete erythropoietin hormone which stimulates RBC formation.

Alpha cells of pancreas produce hormone glucagon.

The cells of rostral adenohypophysis synthesizes hormones of anterior lobe of pituitary.

The cells of bone marrow are responsible for formation of formed elements.

SECTION - B

186. Which of these is not an important component of initiation of parturition in humans ?

(1) Synthesis of prostaglandins

(2) Release of Oxytocin

(3) Release of Prolactin

(4) Increase in estrogen and progesterone ratio

Answer (3)

Sol. At the end of gestation, the completely developed foetus is expelled out. This process is called parturition.

Parturition is controlled by a complex neuroendocrine mechanism.

Estrogen and progesterone ratio increases as estrogen levels rise significantly.

Prostaglandins, which stimulate uterine contractions are also produced that act on myometrium.

Oxytocin, the main hormone, also called as birth hormone is released by maternal pituitary, which brings about strong uterine contractions.

Prolactin is a lactation hormone that has no role in initiation of parturition.

187. Following are the statements with reference to 'lipids'.

(a) Lipids having only single bonds are called unsaturated fatty acids

(b) Lecithin is a phospholipid.

(c) Trihydroxy propane is glycerol.

(d) Palmitic acid has 20 carbon atoms including carboxyl carbon.

(e) Arachidoonic acid has 16 carbon atoms.

Admission Xpress
Career Enhancers . Future Planners . Counsellors

Choose the correct answer from the options given below.

(1) (c) and (d) only

(2) (b) and (c) only

(3) (b) and (e) only

(4) (a) and (b) only

Answer (2)

Sol. The correct option is (2) because lipids having only single bonds are called saturated fatty acids and lipids having one or more C = C double bonds are called unsaturated fatty acids.

Palmitic acid has 16 carbon atoms including carboxyl carbon.

Arachidonic acid has 20 carbon atoms including the carboxyl carbon.

Lecithin is a phospholipid found in cell membrane.

Glycerol has 3 carbons, each bearing a hydroxyl (–OH) group.

188. Match List-I with List-II

List -I		List -II	
(a)	Filariasis	(i)	*Haemophilus influenzae*
(b)	Amoebiasis	(ii)	*Trichophyton*
(c)	Pneumonia	(iii)	*Wuchereria bancrofti*
(d)	Ringworm	(iv)	*Entamoeba histolytica*

Choose the correct answer from the options given below

	(a)	(b)	(c)	(d)
(1)	(iii)	(iv)	(i)	(ii)
(2)	(i)	(ii)	(iv)	(iii)
(3)	(ii)	(iii)	(i)	(iv)
(4)	(iv)	(i)	(iii)	(ii)

Answer (1)

Sol. The correct option is (1).

Filariasis is the disease caused by Wuchereria bancrofti, filarial worm.

Amoebiasis/Amoebic dysentery is caused by a protozoan parasite Entamoeba histolytica in the large intestine of human.

Pneumonia is caused by bacteria like Streptococcus pneumoniae and Haemophilus influenzae .

Ringworm is caused by fungi belonging to genera Microsporum , Trichophyton and Epidermophyton .

189. The Adenosine deaminase deficiency results into

(1) Parkinson's disease

(2) Digestive disorder

(3) Addison's disease

(4) Dysfunction of Immune system

Answer (4)

Sol. Adenosine deaminase (ADA) enzyme is crucial for the immune system to function. Hence, its deficiency results in the dysfunction of immune system.

Hyposecretion of hormones of the adrenal cortex causes Addison's disease.

Parkinson's disease is a long-term degenerative disorder of the central nervous system.

Disorders which affect GIT & associated glands are called digestive disorders.

190. Statement I: The codon 'AUG' codes for methionine and phenylalanine.

Statement II: 'AAA' and 'AAG' both codons code for the amino acid lysine.

In the light of the above statements, choose the correct answer from the options given below.

(1) Both Statement I and Statement II are false

(2) Statement I is correct but Statement II is false

(3) Statement I is incorrect but Statement II is true

(4) Both Statement I and Statement II are true

Answer (3)

Sol. AUG has dual functions, it codes for methionine. It also acts as initiator codon.

AUG does not code for phenylalanine.

Statement II is true.

AdmissionXpress
Career Enhancers . Future Planners . Counsellors

191. Match List - I with List - II

List - I		List - II	
(a)	Adaptive radiation	(i)	Selection of resistant varieties due to excessive use of herbicides and pesticides
(b)	Convergent evolution	(ii)	Bones of forelimbs in Man and Whale
(c)	Divergent evolution	(iii)	Wings of Butterfly and Bird
(d)	Evolution by anthropogenic action	(iv)	Darwin Finches

Choose the correct answer from the options given below.

	(a)	(b)	(c)	(d)
(1)	(iii)	(ii)	(i)	(iv)
(2)	(ii)	(i)	(iv)	(iii)
(3)	(i)	(iv)	(iii)	(ii)
(4)	(iv)	(iii)	(ii)	(i)

Answer (4)

Sol. The correct option is (4)

Adaptive radiation is the process of evolution of different species in a given geographical area starting from a point and literally radiating to other areas of geography, for example : Darwin's finches.

Analogous organs which are not anatomically similar structures though they perform similar functions, are a result of convergent evolution, for example: Wings of butterfly and of birds.

Homologous organs which are anatomically similar structures but perform different functions according to their needs, are a result of divergent evolution, for example : Bones of forelimbs in man and whale.

Evolution by anthropogenic action means evolution due to human interference, for example: Antibiotic resistant microbes, herbicides resistant varieties and pesticide resistant varieties.

192. During muscular contraction which of the following events occur?

(a) 'H' zone disappears

(b) 'A' band widens

(c) 'I' band reduces in width

(d) Myosine hydrolyzes ATP, releasing the ADP and Pi.

(e) Z-lines attached to actins are pulled inwards.

Choose the correct answer from the options given below:

(1) (a), (b), (c), (d) only (2) (b), (c), (d), (e) only

(3) (b), (d), (e), (a) only (4) (a), (c), (d), (e) only

Answer (4)

Sol. The correct option is (4) because the length of A-band is retained. During muscle contraction, the following events occur:

(1) The globular head of myosin acts as ATPase and hydrolyses ATP molecule and eventually leads to the formation of cross bridge.

(2) This pulls the actin filament towards the centre of 'A-band'.

(3) The Z-line attached to these actins are also pulled inwards thereby causing a shortening of the sarcomere.

(4) The thin myofilaments move past the thick myofilaments due to which the H-zone narrows. This reduces the length of I-band but retains the length of A-band.

(5) The myosin then releases ADP+Pi, and goes back to its relaxed state.

193. Which of the following secretes the hormone, relaxin, during the later phase of pregnancy?

(1) Corpus luteum (2) Foetus

(3) Uterus (4) Graafian follicle

Answer (1)

Sol. The hormone relaxin is produced in the later phase of pregnancy. It is produced by the ovary.

Graafian follicle is not formed when the woman is pregnant.

Uterus and foetus do not produce relaxin.

Relaxin is produced by the corpus luteum present in the ovary. Ruptured Graafian follicle is called corpus luteum, which has endocrine function.

AdmissionXpress
Career Enhancers . Future Planners . Counsellors

194. Assertion (A): A person goes to high altitude and experiences 'altitude sickness' with symptoms like breathing difficulty and heart palpitations.

Reason (R): Due to low atmospheric pressure at high altitude, the body does not get sufficient oxygen.

In the light of the above statements, choose the correct answer from the options given below

(1) Both (A) and (R) are true but (R) is not the correct explanation of (A)

(2) (A) is true but (R) is false

(3) (A) is false but (R) is true

(4) Both (A) and (R) are true and (R) is the correct explanation of (A)

Answer (4)

Sol. Altitude sickness can be experienced at high altitude where body does not get enough oxygen due to low atmospheric pressure and causes nausea, fatigue and heart palpitations.

Hence correct option is (4) as [R] is correct explanation of [A].

195. Following are the statements about prostomium of earthworm.

(a) It serves as a covering for mouth.

(b) It helps to open cracks in the soil into which it can crawl.

(c) It is one of the sensory structures.

(d) It is the first body segment.

Choose the correct answer from the options given below.

(1) (a), (b) and (d) are correct

(2) (a), (b), (c) and (d) are correct

(3) (b) and (c) are correct

(4) (a), (b) and (c) are correct

Answer (4)

Sol. The anterior end of the earthworm has mouth which has covering called prostomium.

Prostomium acts as a wedge to force open cracks in the soil.

Prostomium has receptors, so it is sensory in function.

The first body segment of earthworm is the peristomium

196. Match List-I with List-II

List -I		List -II	
(a)	Scapula	(i)	Cartilaginous joints
(b)	Cranium	(ii)	Flat bone
(c)	Sternum	(iii)	Fibrous joints
(d)	Vertebral column	(iv)	Triangular flat bone

Choose the correct answer from the options given below

	(a)	(b)	(c)	(d)
(1)	(ii)	(iii)	(iv)	(i)
(2)	(iv)	(ii)	(iii)	(i)
(3)	(iv)	(iii)	(ii)	(i)
(4)	(i)	(iii)	(ii)	(iv)

Answer (3)

Sol. The correct option is (3).

Scapula is a large triangular flat bone situated in the dorsal part of the thorax between the second and the seventh ribs.

Fibrous joint is shown by the flat skull bones which fuse end-to-end with the help of dense fibrous connective tissues in the form of sutures, to form the cranium.

Sternum is a flat bone on the ventral midline of thorax.

Cartilaginous joints between the adjacent vertebrae in the vertebral column permits limited movements.

197. Match Lis t-I with List - II

List - I		List - II	
(a)	Allen's Rule	(i)	Kangaroo rat
(b)	Physiological adaptation	(ii)	Desert lizard
(c)	Behavioural adaptation	(iii)	Marine fish at depth
(d)	Biochemical adaptation	(iv)	Polar seal

AdmissionXpress
Career Enhancers . Future Planners . Counsellors

Choose the correct answer from the options given below.

	(a)	(b)	(c)	(d)
(1)	(iv)	(i)	(iii)	(ii)
(2)	(iv)	(i)	(ii)	(iii)
(3)	(iv)	(iii)	(ii)	(i)
(4)	(iv)	(ii)	(iii)	(i)

Answer (2)

Sol. Polar seal generally has shorter ears and limbs (extremities) to minimise heat loss. This is with reference to Allen's rule.

Kangaroo rat exhibits physiological adaptation.

Desert lizard shows behavioural adaptation. They lack the physiological ability to cope-up with extreme temperature but manage the body temperature by behavioural means.

Marine fishes at depth are adapted biochemically to survive in great depths in ocean.

198. W hich one of the following statements about Histones is wrong ?

(1) The pH of histones is slightly acidic

(2) Histones are rich in amino acids - Lysine and Arginine

(3) Histones carry positive charge in the side chain

(4) Histones are organized to form a unit of 8 molecules

Answer (1)

Sol. Histones are rich in basic amino acids residue lysine and arginine with charged side chain.

There are five types of histone proteins i.e., H_1, H_2A, H_2B, H_3 and H_4. Four of them occur in pairs to produce a unit of 8 molecules (histone octamer)

The pH of histones is basic.

199. Identify the types of cell junctions that help to stop the leakage of the substances across a tissue and facilitation of communication with neighbouring cells via rapid transfer of ions and molecules.

(1) Tight junctions and Gap junctions, respectively

(2) Adhering junctions and Tight junctions, respectively.

(3) Adhering junctions and Gap junctions, respectively

(4) Gap junctions and Adhering junctions, respectively

Answer (1)

Sol. Three types of junctions are found in tissues

Tight junctions stop leakage of substances from leaking across a tissue.

Adhering junctions cement and keep neighbouring cells together.

Gap junctions or communication junctions facilitate communication between cells by connecting the cytoplasm of adjoining cells.

200. Which of the following is not a step in Multiple Ovulation Embryo Transfer Technology (MOET)?

(1) Cow yields about 6-8 eggs at a time

(2) Cow is fertilized by artificial insemination

(3) Fertilized eggs are transferred to surrogate mothers at 8-32 cell stage

(4) Cow is administered hormone having LH like activity for super ovulation

Answer (4)

Sol. Multiple Ovulation Embryo Transfer Technology is used for herd improvement in short time.

Cows are administered hormones, with FSH-like activity for superovulation.

8-32 celled embryos are transferred to surrogate mothers.

6-8 eggs are produced per cycle.

Cows can be fertilised by artificial insemination.

❑ ❑ ❑

AdmissionXpress Career Enhancers . Future Planners . Counsellors

AdmissionXpress
Career Enhancers . Future Planners . Counsellors